Different ways to show the number:

55

Base ten

Part whole

Ten frames

Numeral

Word

Draw it

Tally

1 more & 1 less box

– 1

+ 1

masterthecurriculum.co.uk

Can you systematically write calculations at give the total of the number of the week?

0	+	55	=	55
1	+	54	=	55

masterthecurriculum.co.uk