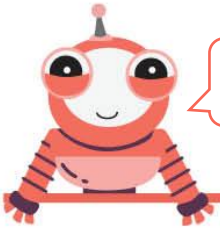

As recommended by gov.uk

Home Learning Pack

Year 1

Week 8

15/06/2020

Take a picture while you work through this booklet and tweet us **@ClassroomSecLtd** using the hashtags **#CSKids** and **#HomeLearningHero** to be in with a chance of winning a month's subscription to **classroomsecrets.co.uk**.

Monday – Make Arrays

1. Match the arrays to the correct number sentence.

A. 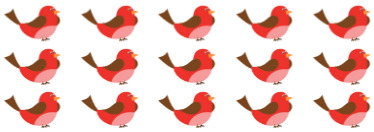

10 + 10 = 20

B. 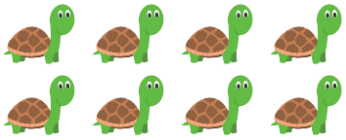

2 + 2 + 2 + 2 = 8

C. 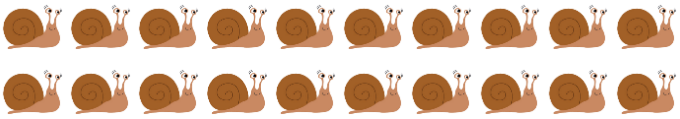

5 + 5 + 5 = 15

2. Complete the number sentences to match the statements.

There are 2 rows.
There are 5 columns.

☐ + ☐ + ☐ + ☐ + ☐ = ☐

There are 10 rows.
There are 3 columns.

☐ + ☐ + ☐ = ☐

There are 5 rows.
There are 4 columns.

☐ + ☐ + ☐ + ☐ = ☐

3.

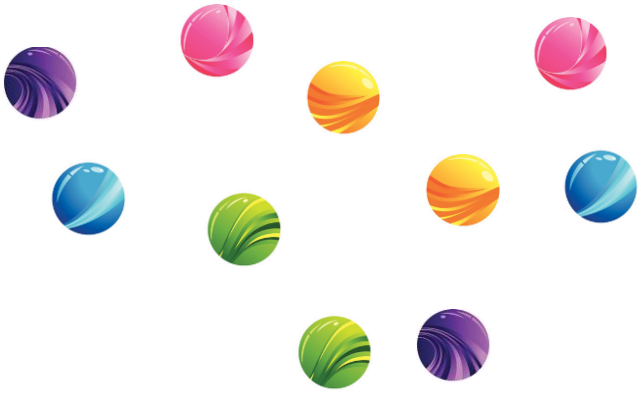

Draw 2 different arrays using these marbles.

© Classroom Secrets Limited 2020

Monday – Rhyming Challenge

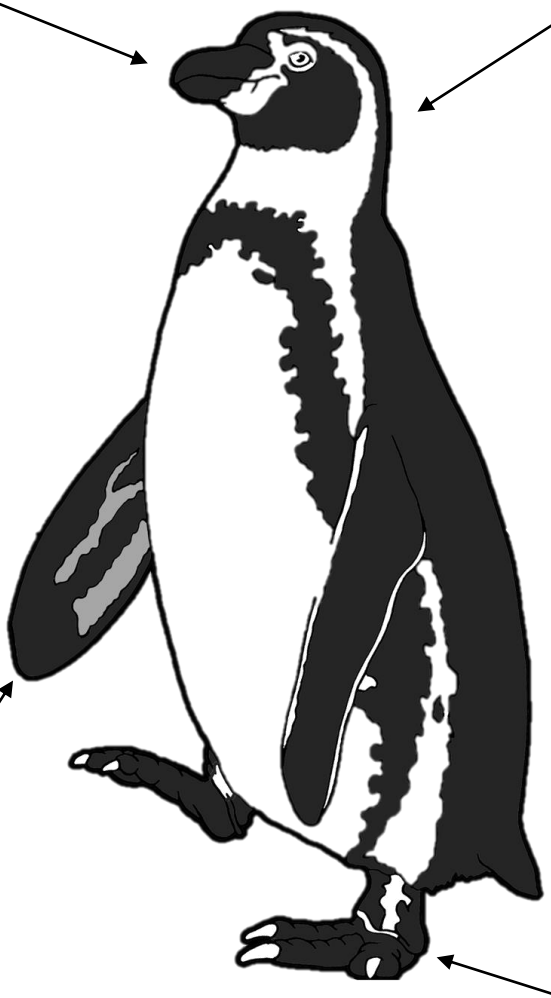

Add a rhyming word for each labelled word in the picture. One has been done for you.

beak
sneak _____

head
_____

tail
_____

wing
_____

feet
_____

Write a silly sentence or more about the picture. Use the labelled words and rhyming words to help you.

_____

_____

_____

_____

© Classroom Secrets Limited 2020

Tuesday – Making Doubles

1.

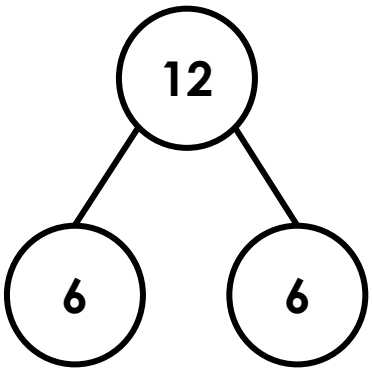

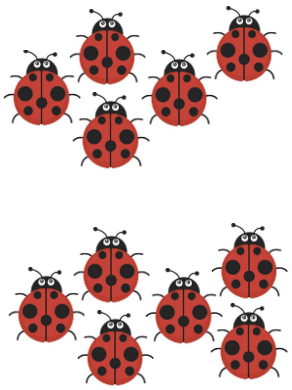

Circle the odd one out.

6 + 6 = 12

2. Complete the part-whole models below.

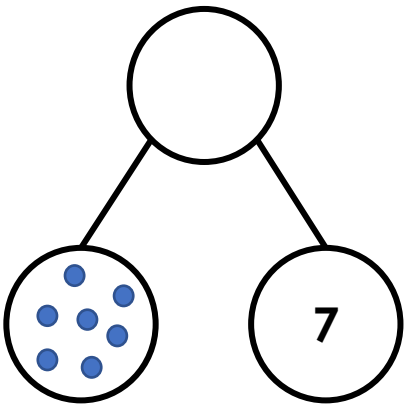

A.

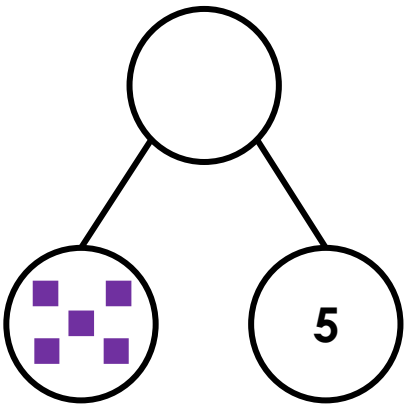

B.

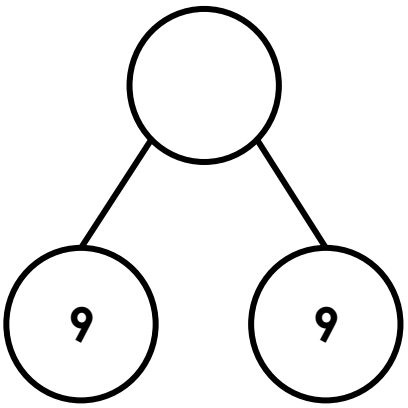

C.

3.

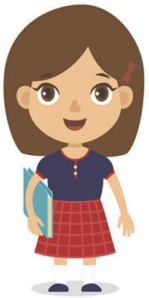

Tia thinks that all of the calculations below are correct. Is she right? Explain why.

Double 10 is 20

Double 6 is 14

Double 8 is 16

© Classroom Secrets Limited 2020

Tuesday – Using '–s' to Make Plurals

1. Add '–s' to the words below to match the pictures.

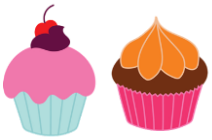

cake ___

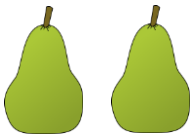

pear ___

2.

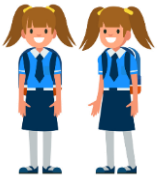

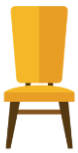

Circle the nouns that match the pictures.

girl	chairs
girls	chair

3.

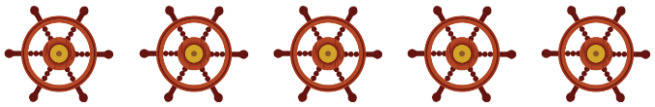

Complete the sentence to match the picture. Use the word bank.

There are five _____ .

wheels	wheel	weels

4. Sort the words into the table.

plate pies

toes glass

Singular	Plural

5.

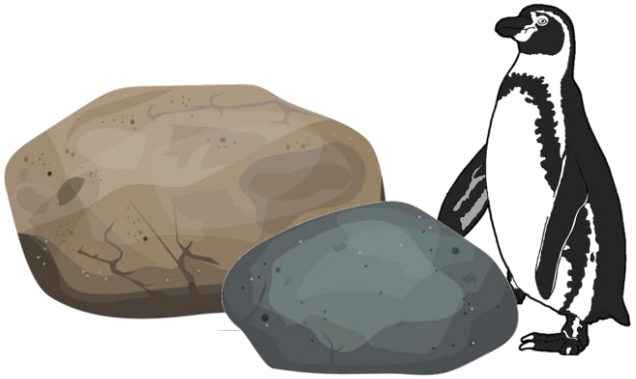

Change the words from singular to plural.

Singular	Plural
bird	
wing	
eye	
rock	

Choose one of the plurals and write a sentence. Remember to use a capital letter and full stop.

© Classroom Secrets Limited 2020

Wednesday – Sharing Equally

1.

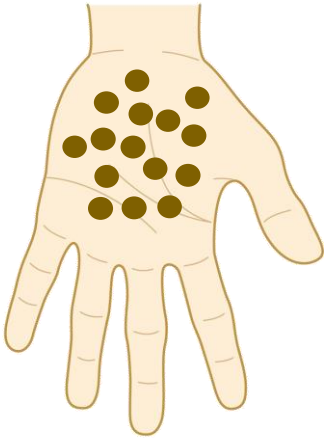

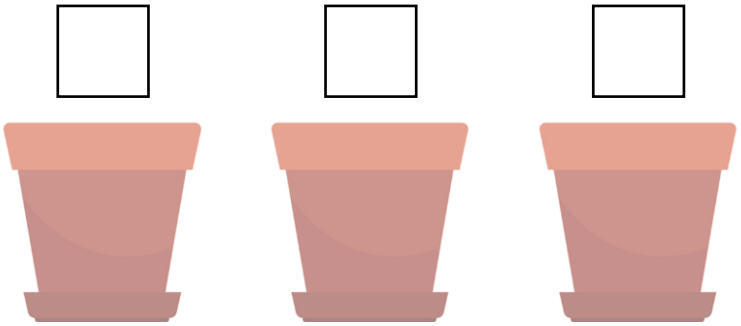

Bob has 15 seeds. He shares them between 3 plant pots. Share the seeds equally to show how many he put in each pot.

2.

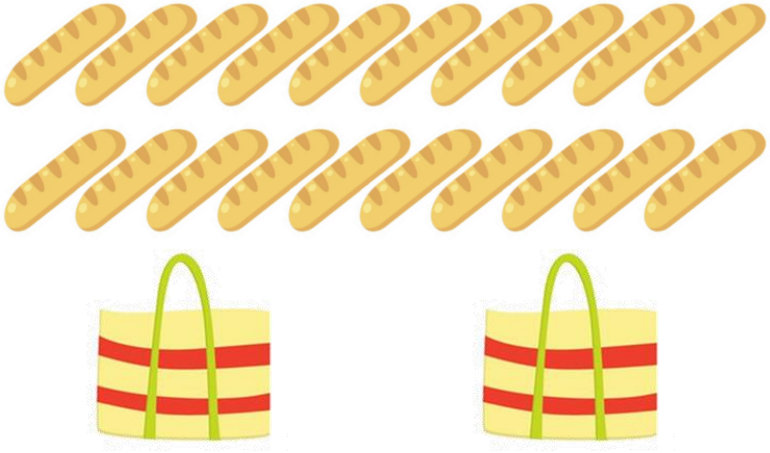

The bread sticks are shared between two bags. Circle the number to show how many bread sticks will be in each bag.

8

9

10

3.

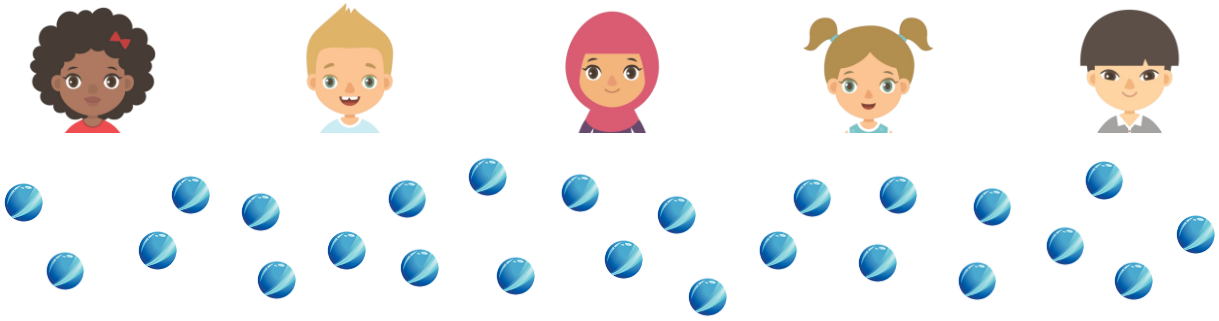

True or false? If 25 marbles are shared equally between 5 children, they will get 4 marbles each. Prove it!

© Classroom Secrets Limited 2020

Wednesday – Using '–es' to Make Plurals

1.

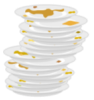

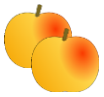

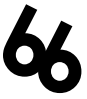

Add '–es' to the words and match them to the pictures.

peach_____

six_____

dish_____

3. Sort these words into the table.

correct use of –es	incorrect use of –es

pitches boates haires

foxes birdes brushes

2.

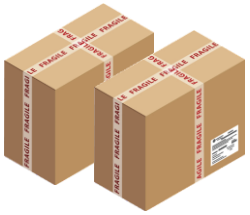

Circle the correct spelling to match the picture.

boxs boxes

box boxess

4. Use the first sentence to complete the second sentence.

Olivia has a hutch in her garden for her rabbit.

Olivia has two _____ in her garden for her rabbits.

5.

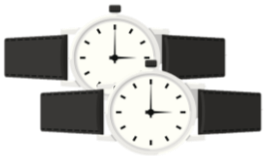

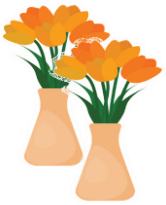

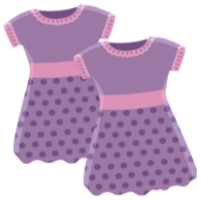

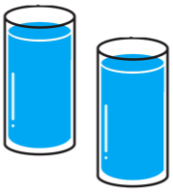

Change the words from singular to plural.

Singular	Plural
watch	
bunch	
dress	
glass	

Choose one of the plurals and write a sentence. Remember to use a capital letter and full stop.

© Classroom Secrets Limited 2020

Thursday – Make Equal Groups – Grouping

1. Make equal groups to complete the boxes.

A. I can make ☐ groups of 5 gems.

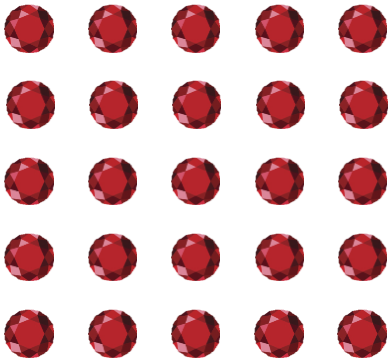

B. I can make ☐ groups of 2 gems.

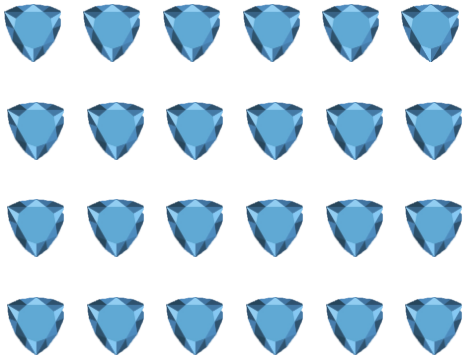

2.

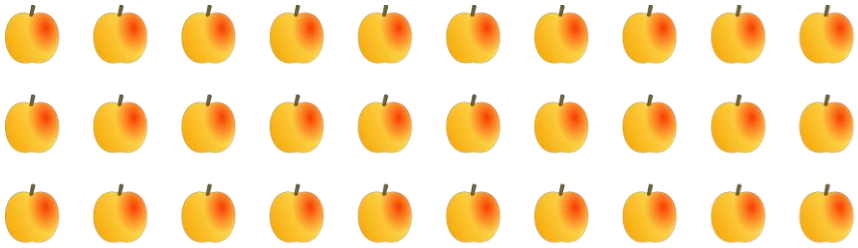

Use the images to make equal groups and complete the statements below.

There are ☐ groups of 10 fruit.

There are ☐ groups of 5 fruit.

There are ☐ groups of 2 fruit.

3.

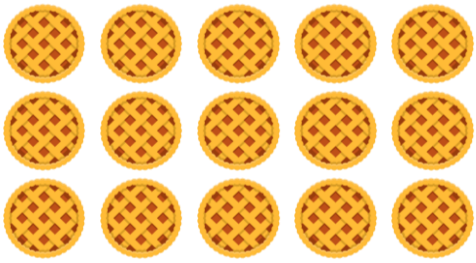

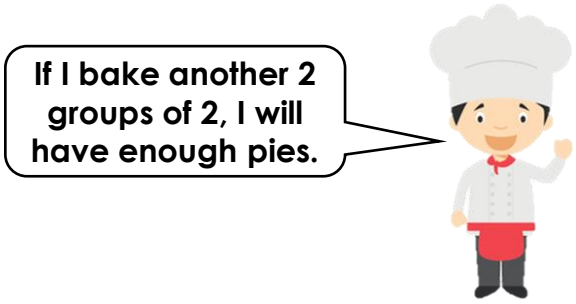

Bill the baker wants to make 25 pies. He has already baked 3 groups of 5.

Is Bill correct? Explain your answer.

© Classroom Secrets Limited 2020

Thursday – Adding '–s' or '–es'

1. Sort the words into the table.

add '–s'	add '–es'

dish | shape | class
tree | brush | ear

2. Match the noun to the correct plural spelling.

race	races
	racees
bench	benches
	benchs
heel	heeles
	heels

3. Complete the table.

	singular	plural
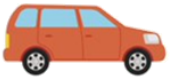	car	
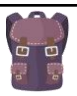	bag	
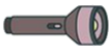	torch	

4.

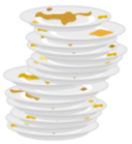

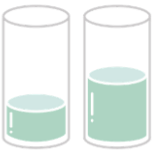

Use the word bank to complete the sentence.

dish | glass

The _____ and _____ are dirty.

5.

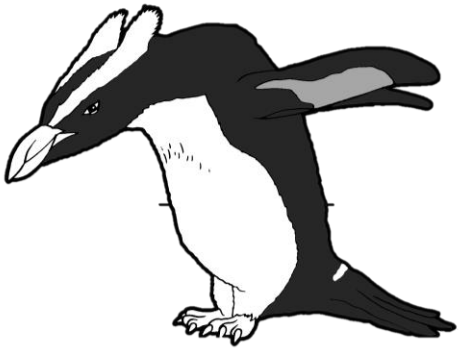

Change the words from singular to plural.

Singular	Plural
tail	
beach	
bus	
wing	

Choose one of the plurals and write a sentence. Remember to use a capital letter and full stop.

© Classroom Secrets Limited 2020

Friday – Reading Comprehension
Penguins

Read the information on the next page and answer the questions.

1. Complete the table by putting a ✓ in the correct places.

Penguin	Builds a nest	Lives in a cold place	Lives in a hot place	Digs a hole
Emperor				
Snares				
Adelie				
Little				

2. What do penguins use their wings for?

3. What is the name of the biggest penguin?

4. What adjective is used to describe an Adelie penguin's tail?

5. Why do you think the writer has put the information in boxes?

6. Do you think all penguins lay eggs?

© Classroom Secrets Limited 2020

Penguins

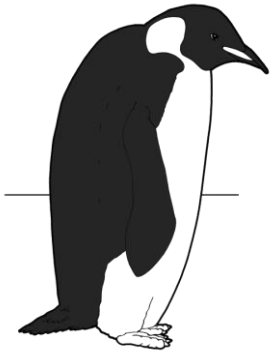

Penguins live in hot and cold places. They have wings but they cannot fly. They use their wings to swim. There are 17 different sorts of penguin.

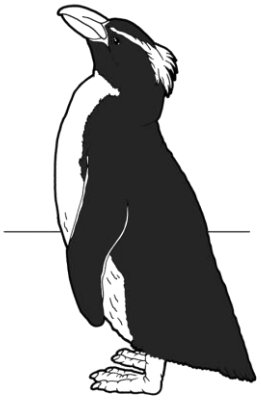

This is an Emperor penguin. It is the biggest. They live in a very cold place. It is called Antarctica. They catch fish from the sea to eat.

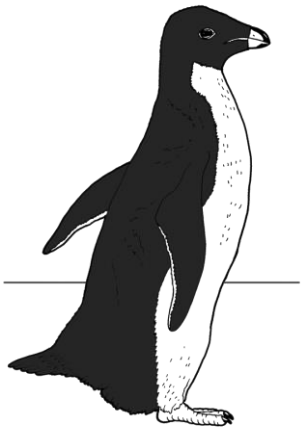

This is a Snares penguin. They live on a hot island. The female penguin lays 2 eggs in a nest. The first one is a lot smaller than the second one.

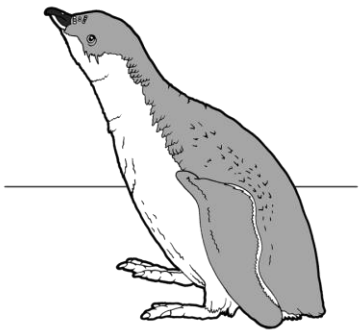

This is an Adelie penguin. They have long tails. The female penguin lays her eggs in a nest of pebbles and moss. They live close to sea ice.

This is a Little penguin. It is the smallest penguin. It lives in a hot place. They like to make a hole in the ground to lay their eggs.

© Classroom Secrets Limited 2020