Different ways to show the number:

70

Base ten

Ten frames

Part whole

1 more & 1 less box

– 1

+ 1

Tally

Draw it

Word

Numeral

masterthecurriculum.co.uk

Can you systematically write calculations at give the total of the number of the week?

0	+	70	=	70
1	+	69	=	70

masterthecurriculum.co.uk