Let's go to the Arctic

Today we will be:

Exploring the Arctic Circle.

NEXT

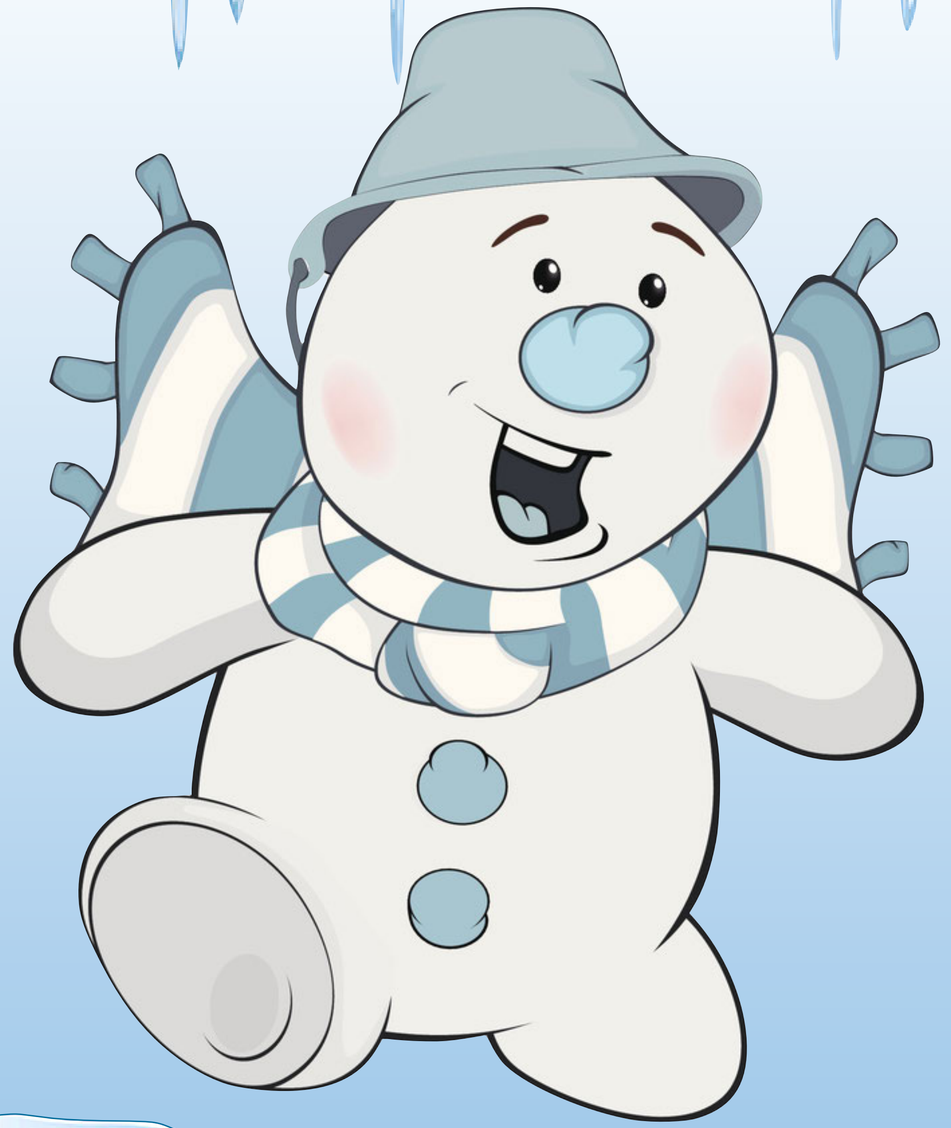

Let’s explore a frrrreezing place.
Get your scarves, hats and gloves ready for a brrrrrrilliant and chilly adventure!

BACK

NEXT

Where in the world would you find people dressed like this?

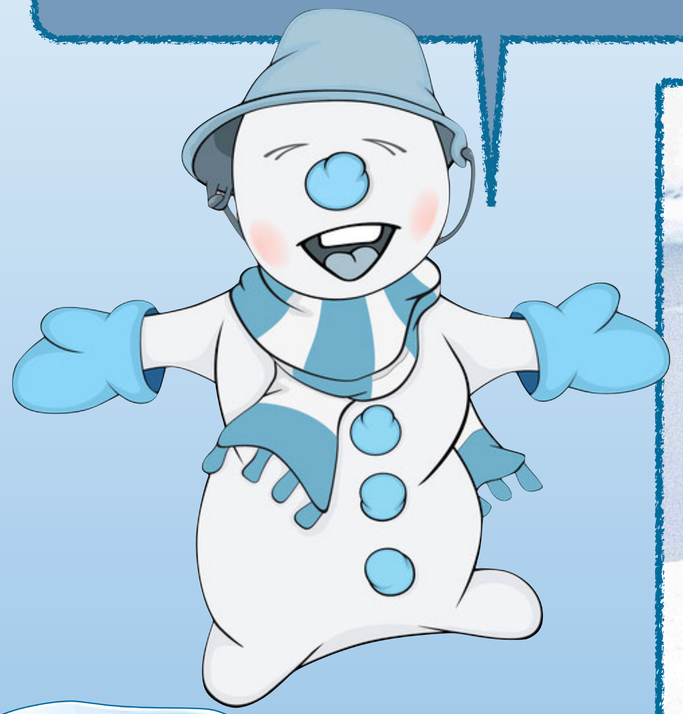

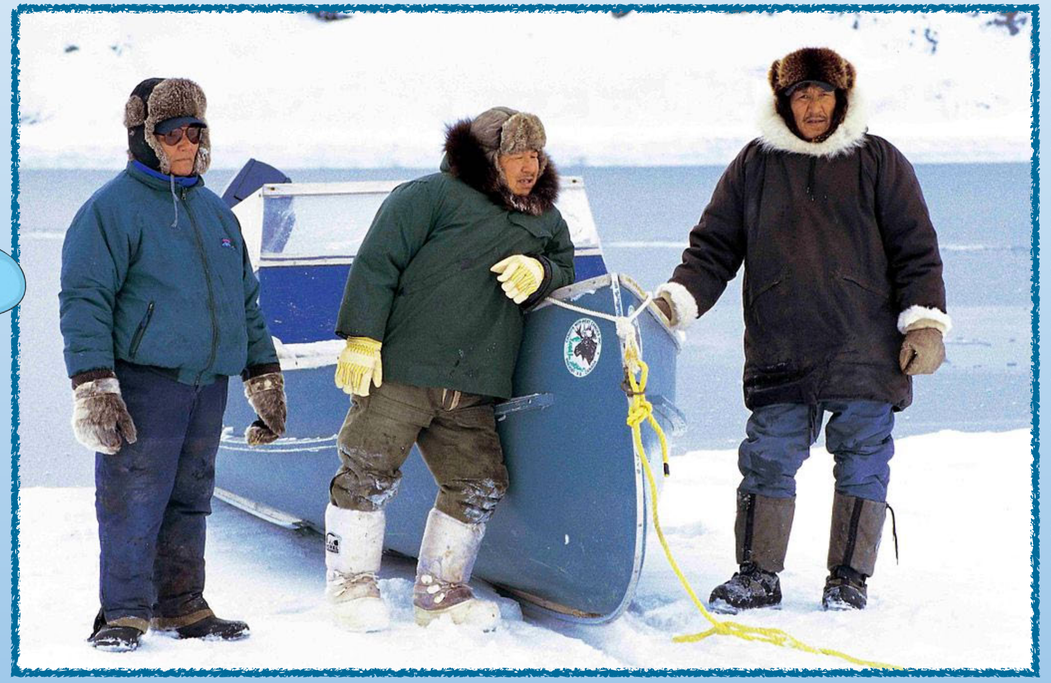

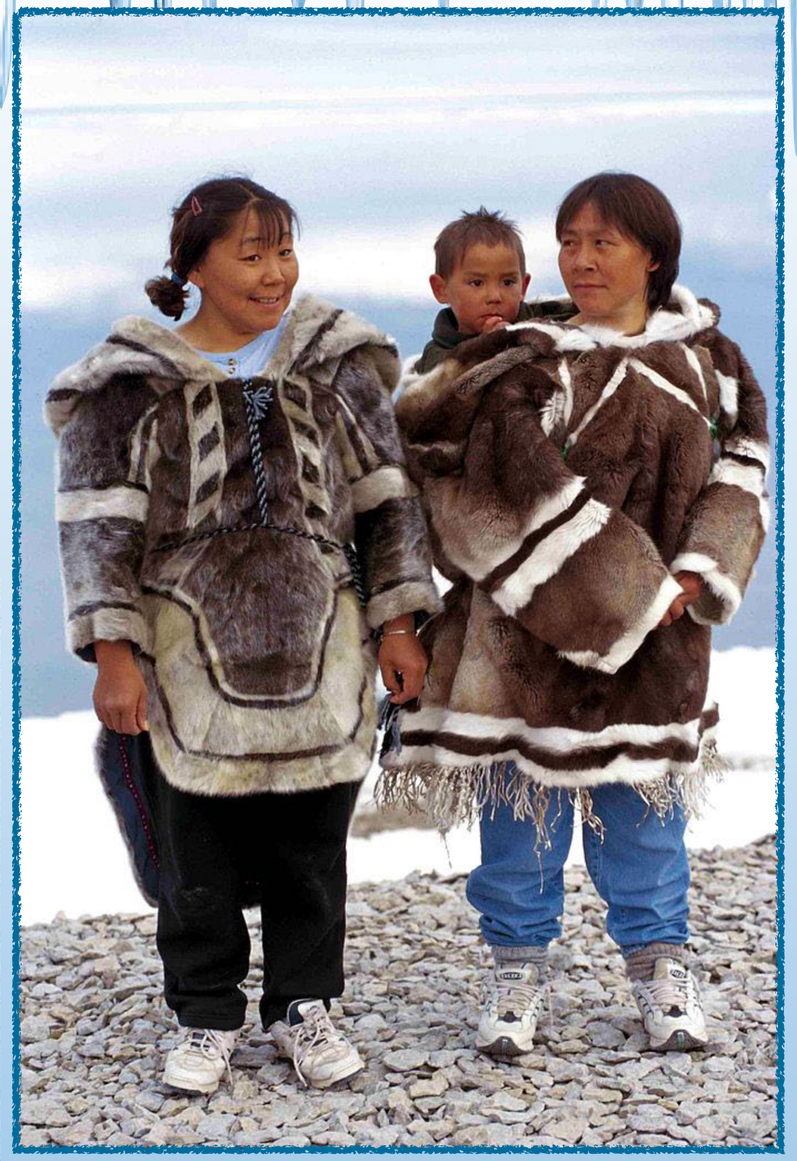

Photo Attribution: Ansgar Walk

BACK

NEXT

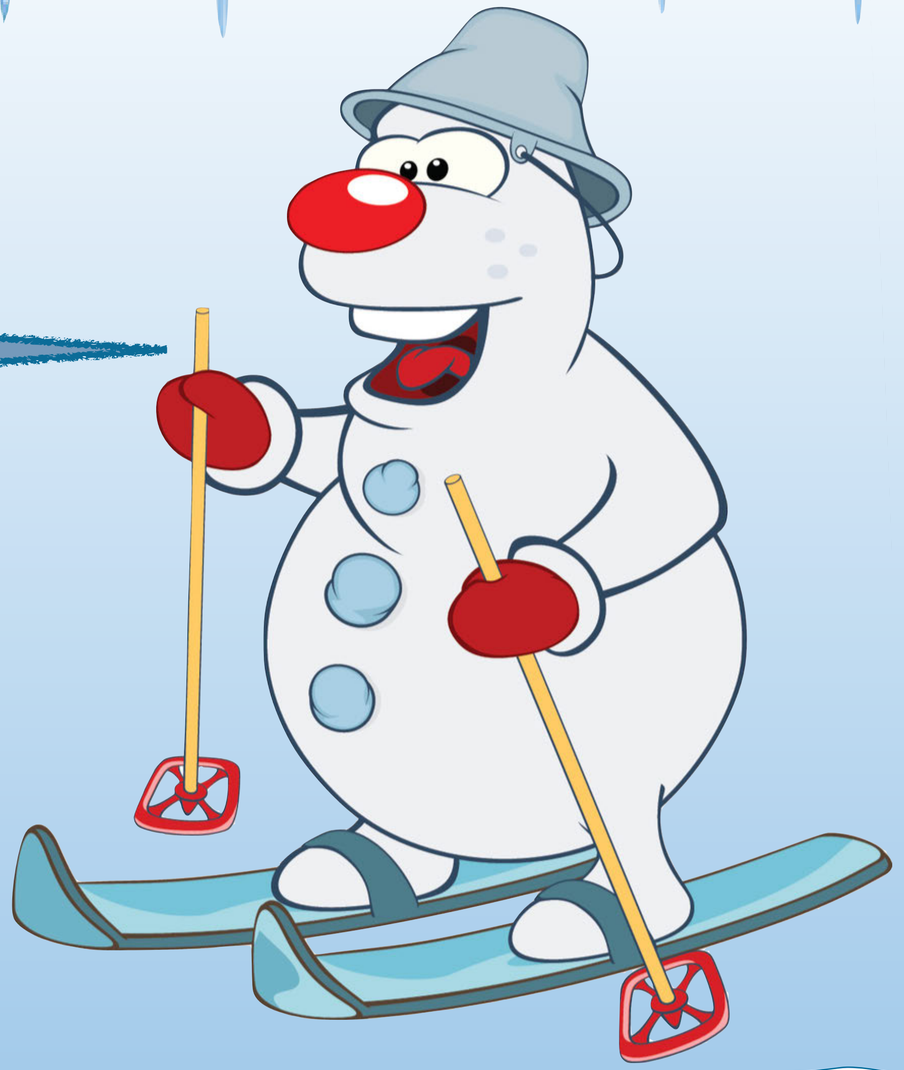

The answer is...
the Arctic.
Did you guess correctly? Do you know where the Arctic is?

BACK

NEXT

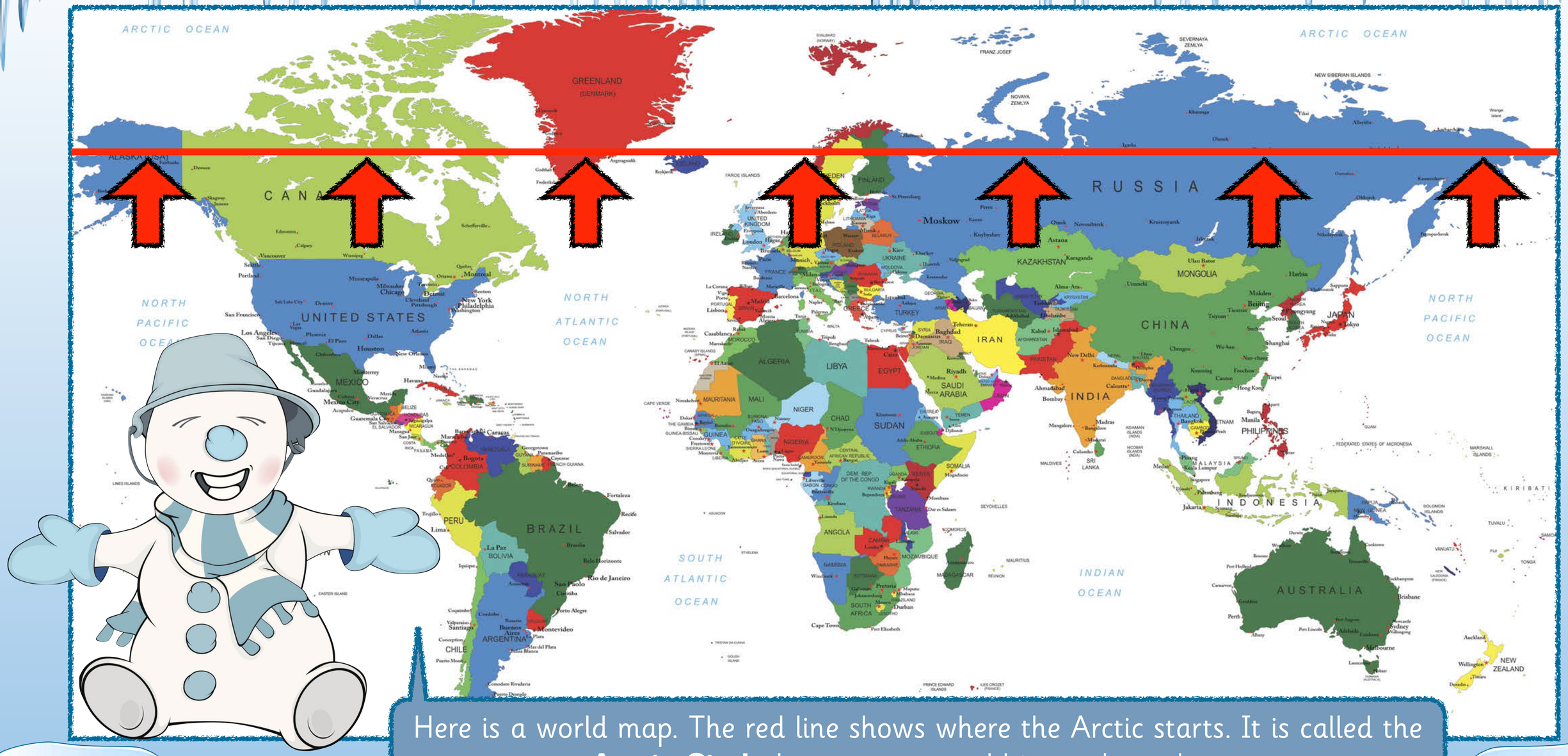

Here is a world map. The red line shows where the Arctic starts. It is called the **Arctic Circle** because our world is a sphere shape.

BACK

NEXT

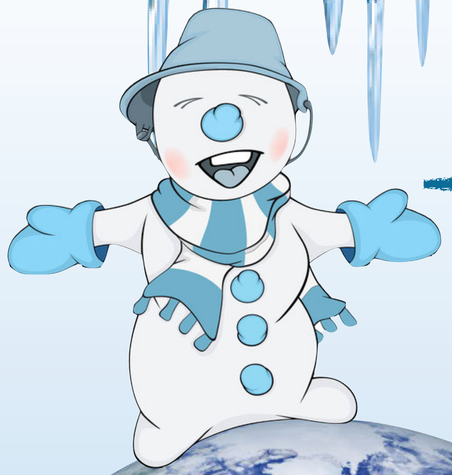

Our world is a sphere. We call it a globe. The Arctic Circle is at the top of the globe.

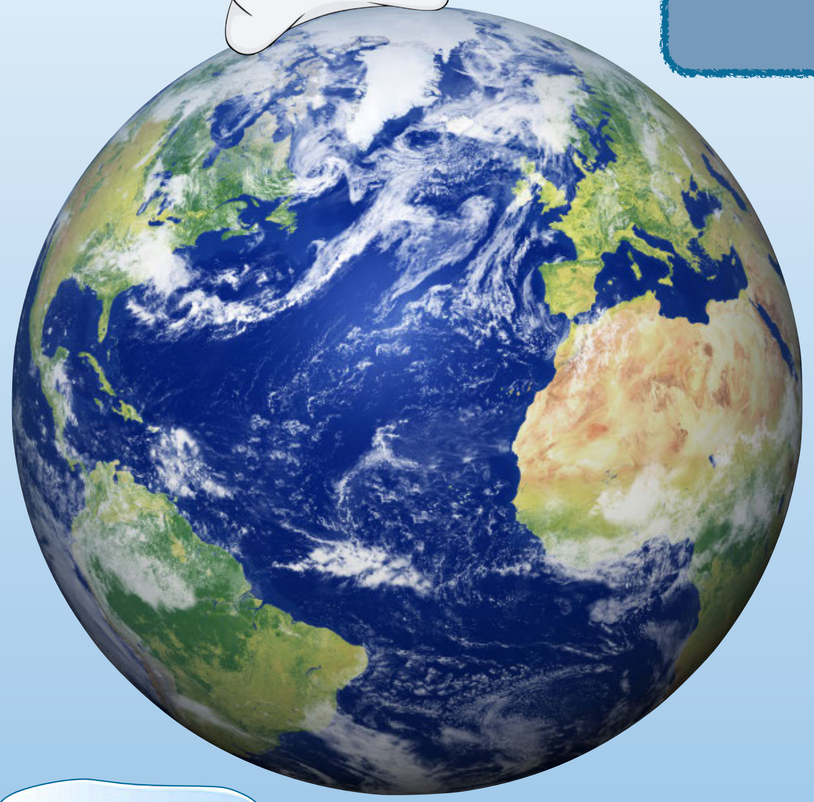

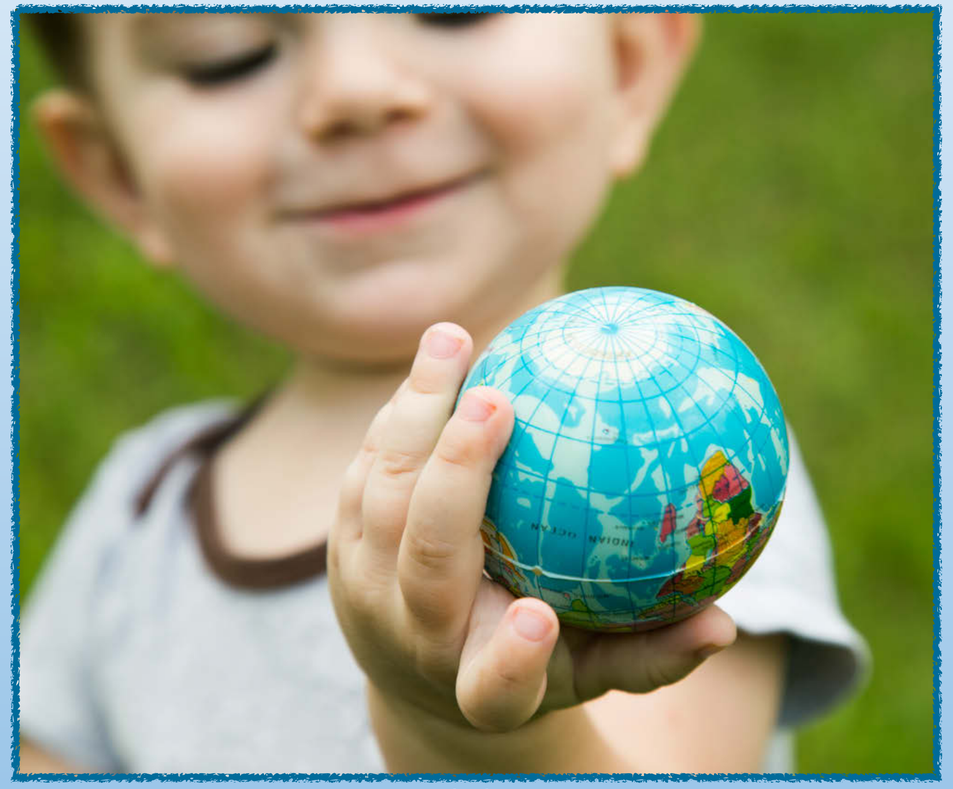

This is the Arctic Circle on a globe.

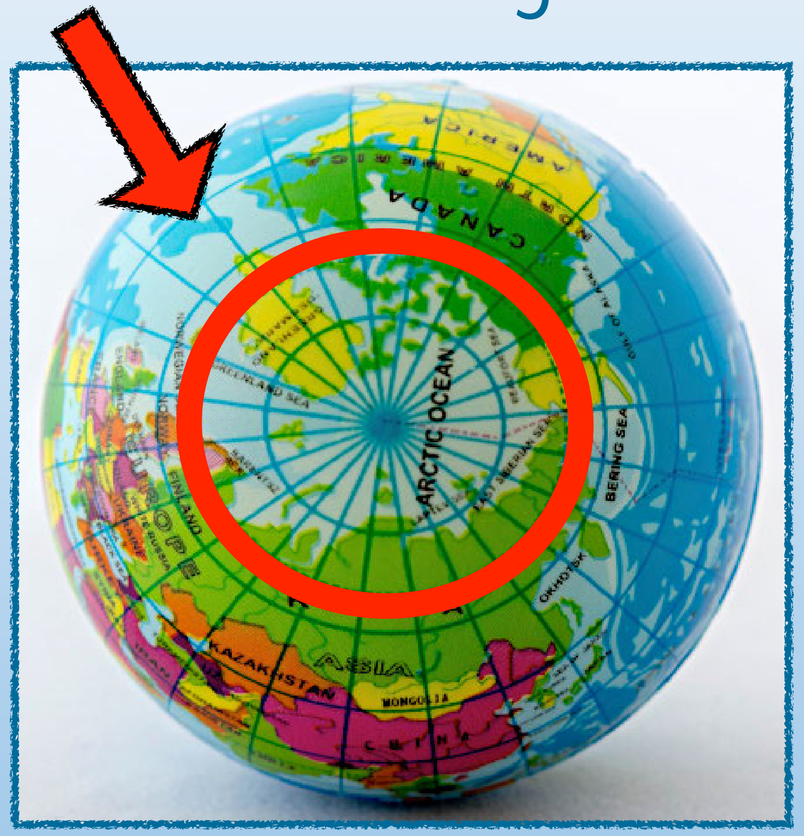

BACK

NEXT

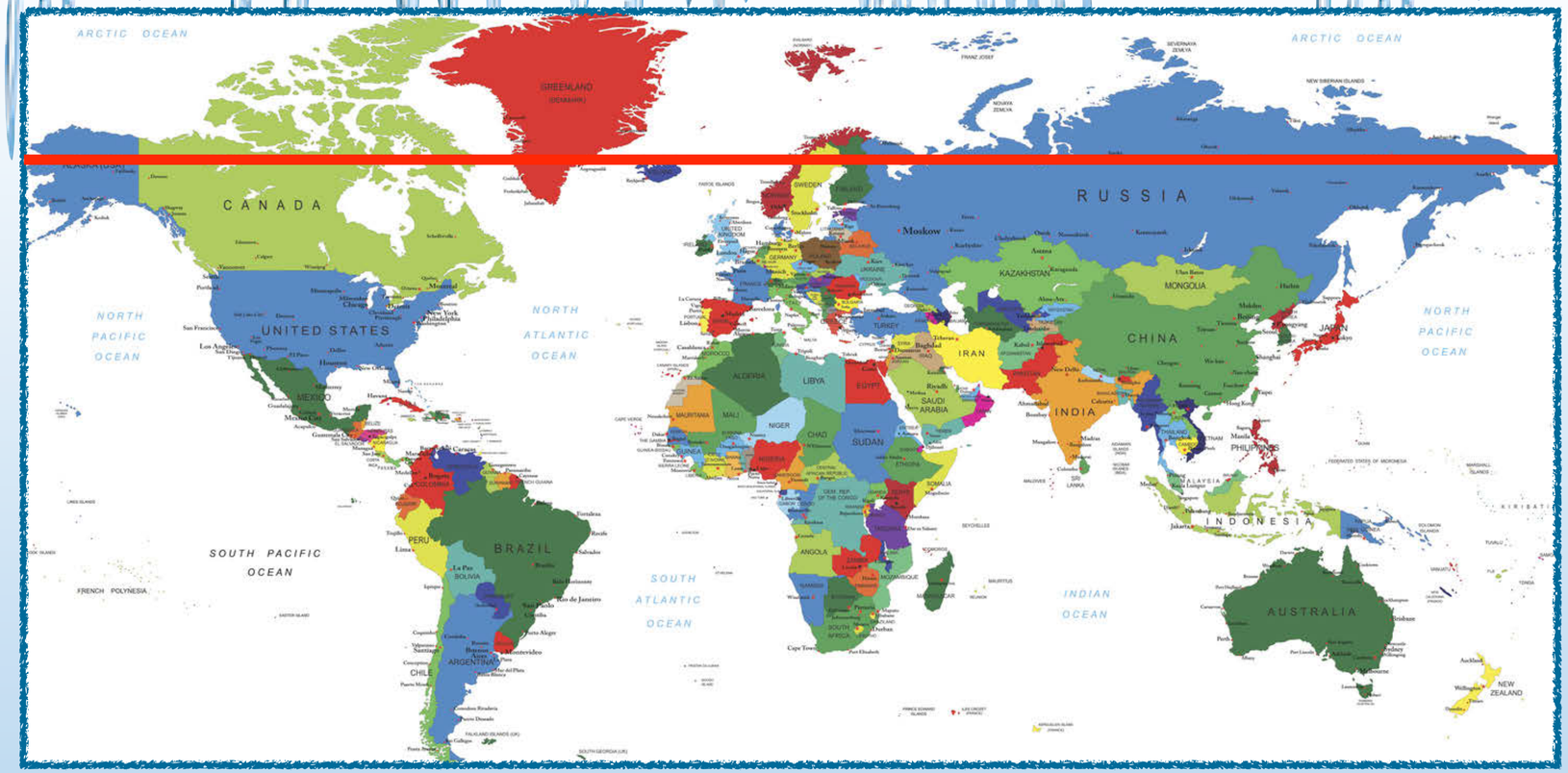

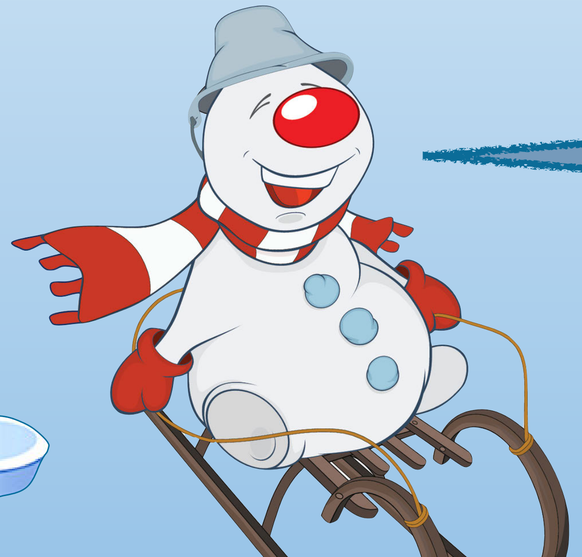

Can you see which countries are part of the Arctic Circle?

Some countries have parts of their land above the Arctic Circle line. These areas are the Arctic.

BACK

NEXT

Norway

Sweden

Finland

Alaska (U.S.A.)

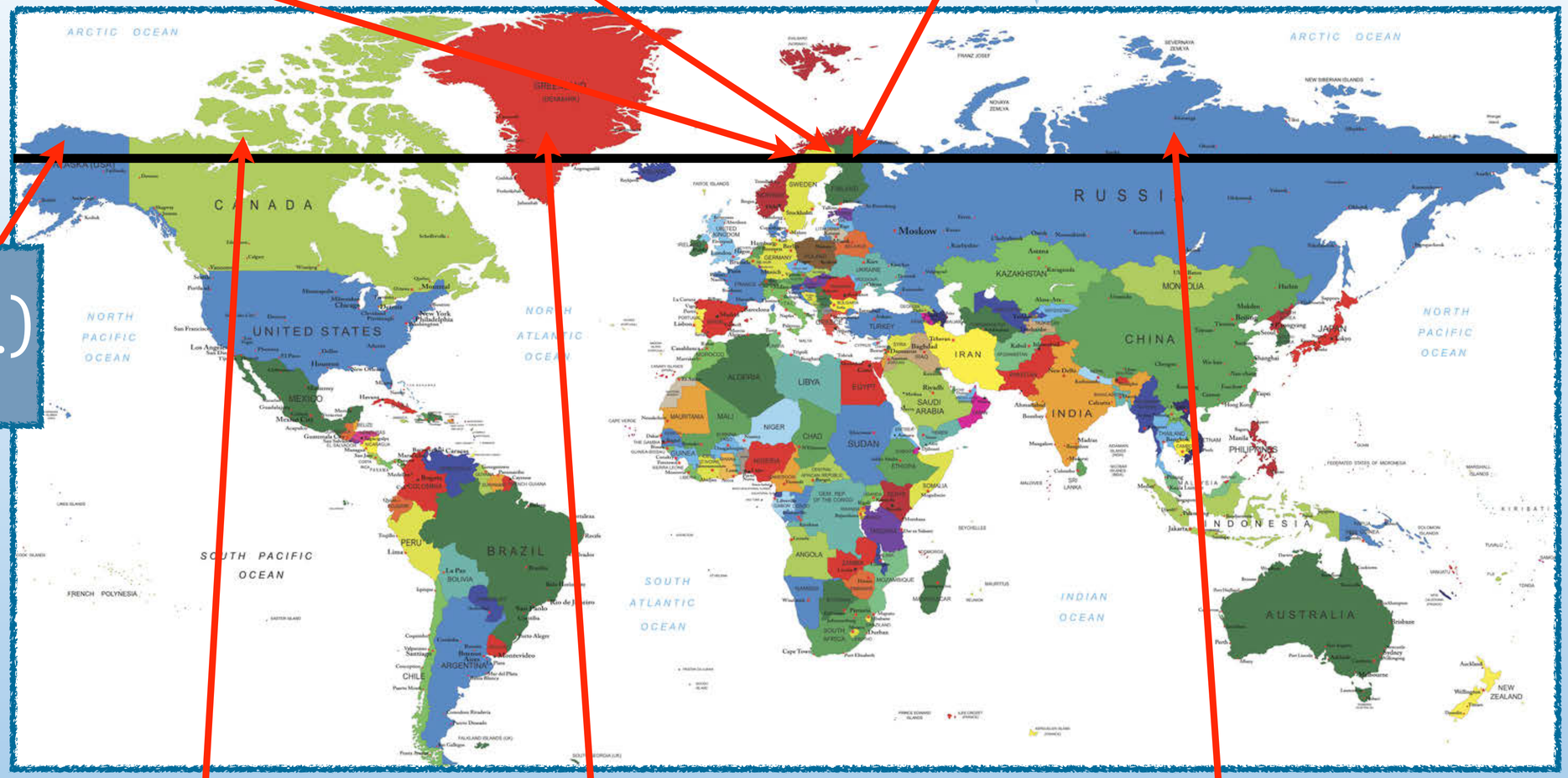

Canada

Greenland

Russia

BACK

NEXT

www.planbee.com

The northern parts of these countries: **Alaska (U.S.A.)**, **Canada**, **Greenland**, **Norway**, **Sweden**, **Finland** and **Russia** are in the Arctic Circle.

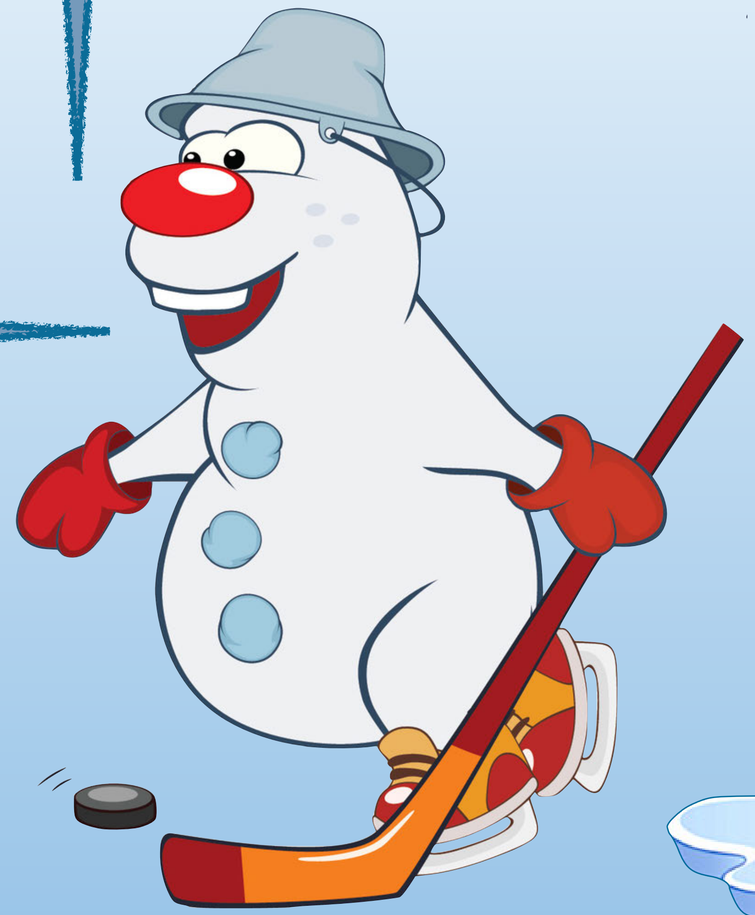

What do you think the towns in these areas look like?

Think, pair, share

BACK

NEXT

Alaska (U.S.A.)

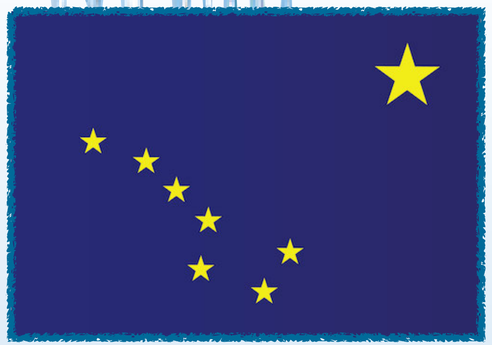

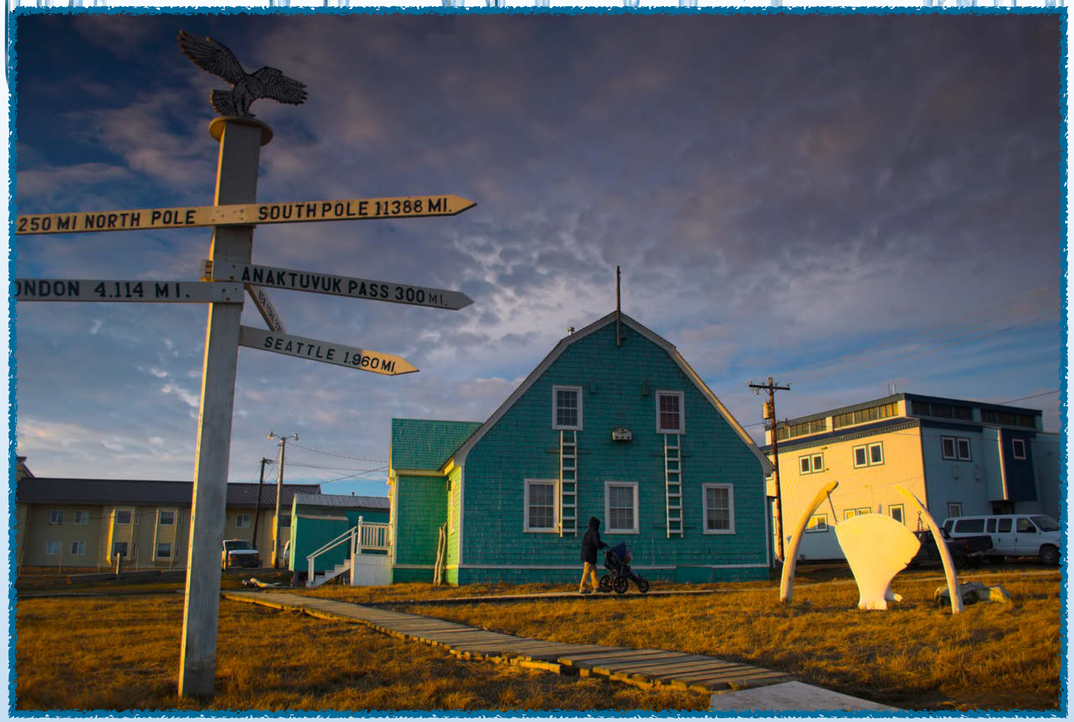

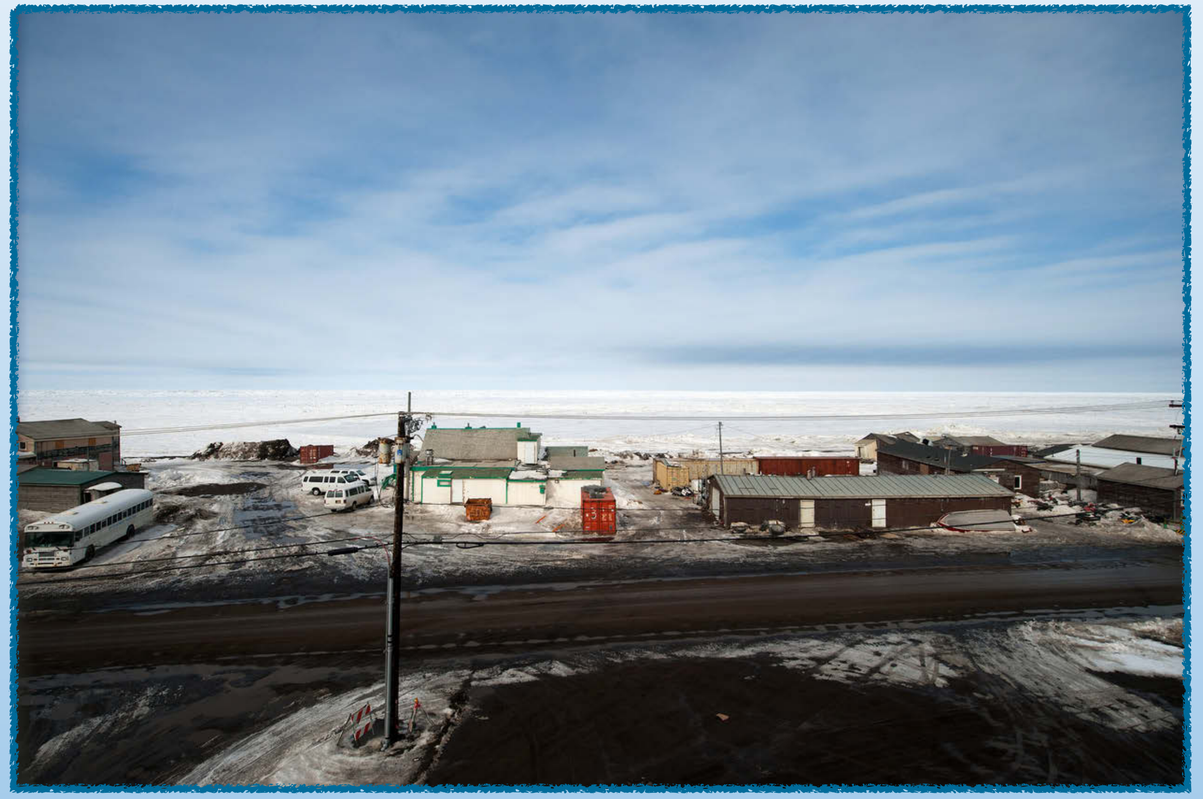

This is Barrow.
What can you see?

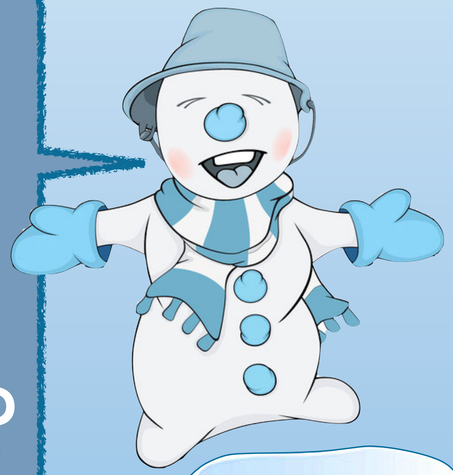

What does the
Alaskan flag look like?

BACK

NEXT

Greenland

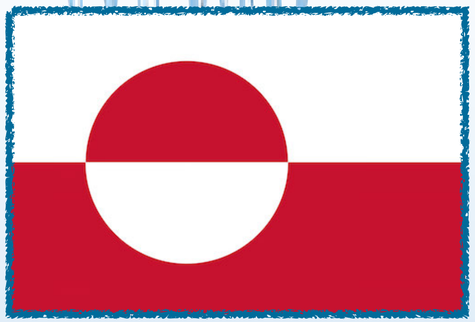

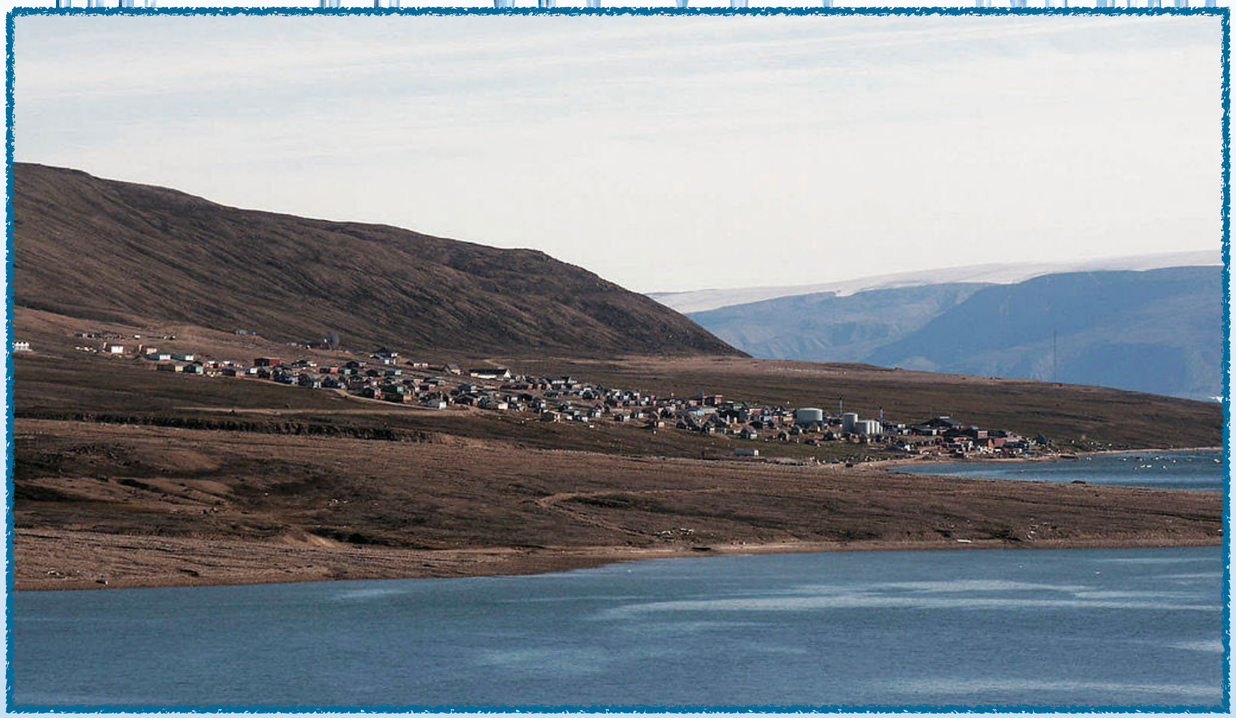

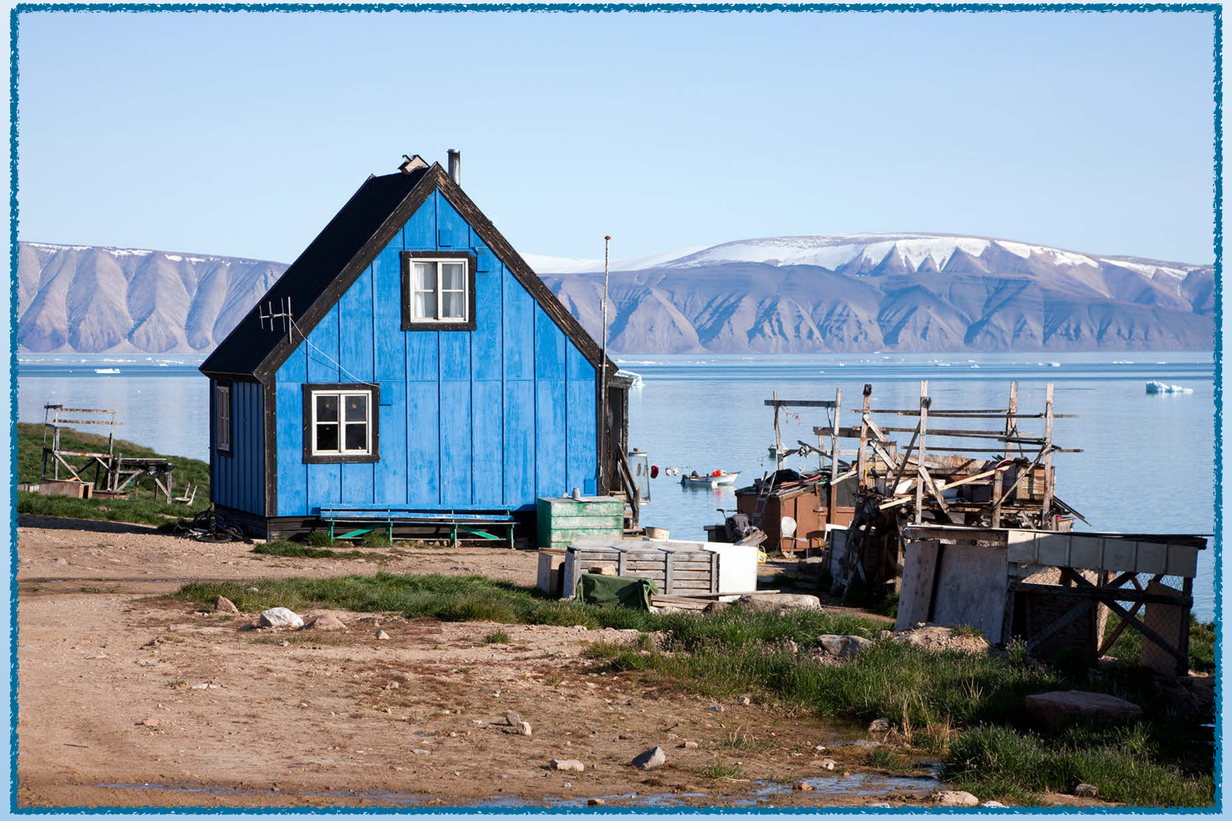

This is
Qaanaaq (car-nak).
What can you see?

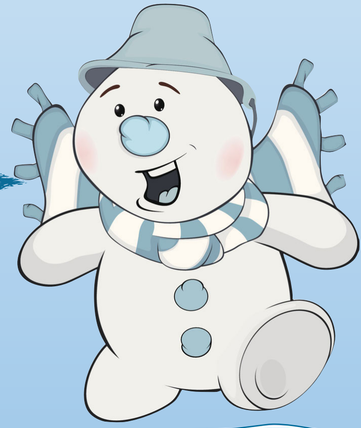

What does the
Greenlandic flag look like?

BACK

NEXT

Canada

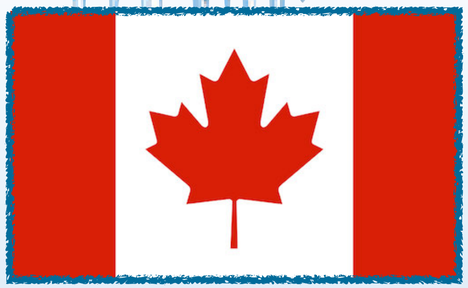

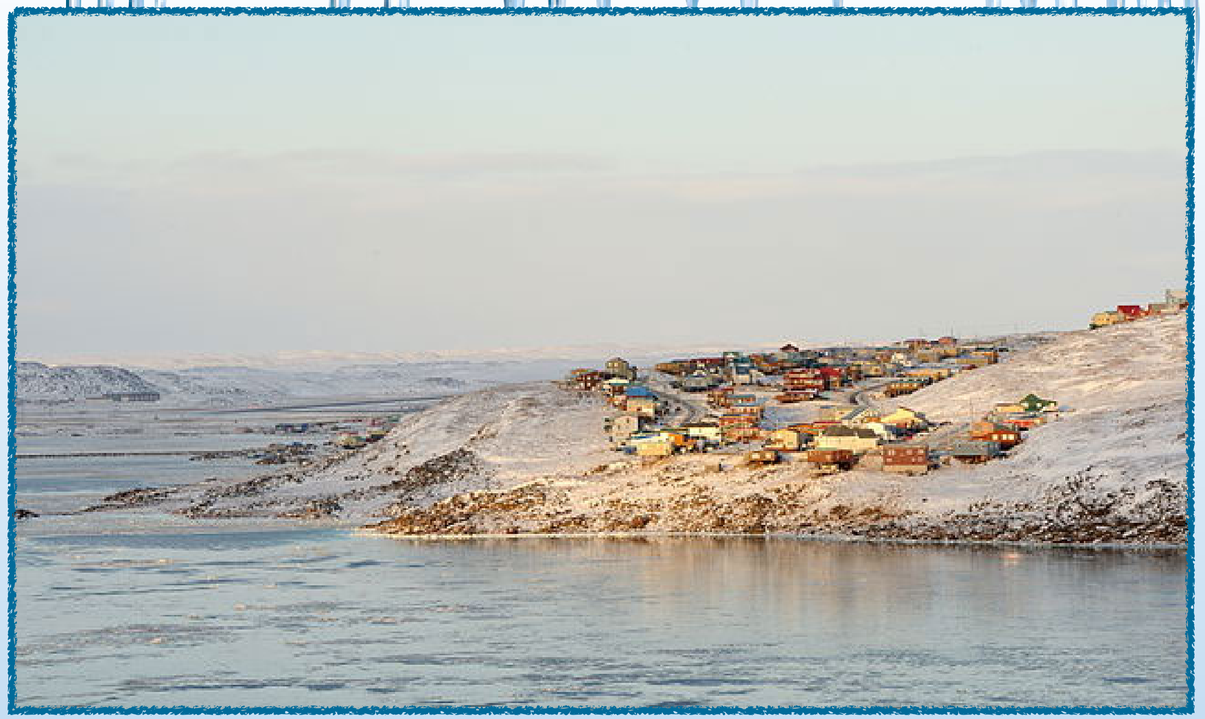

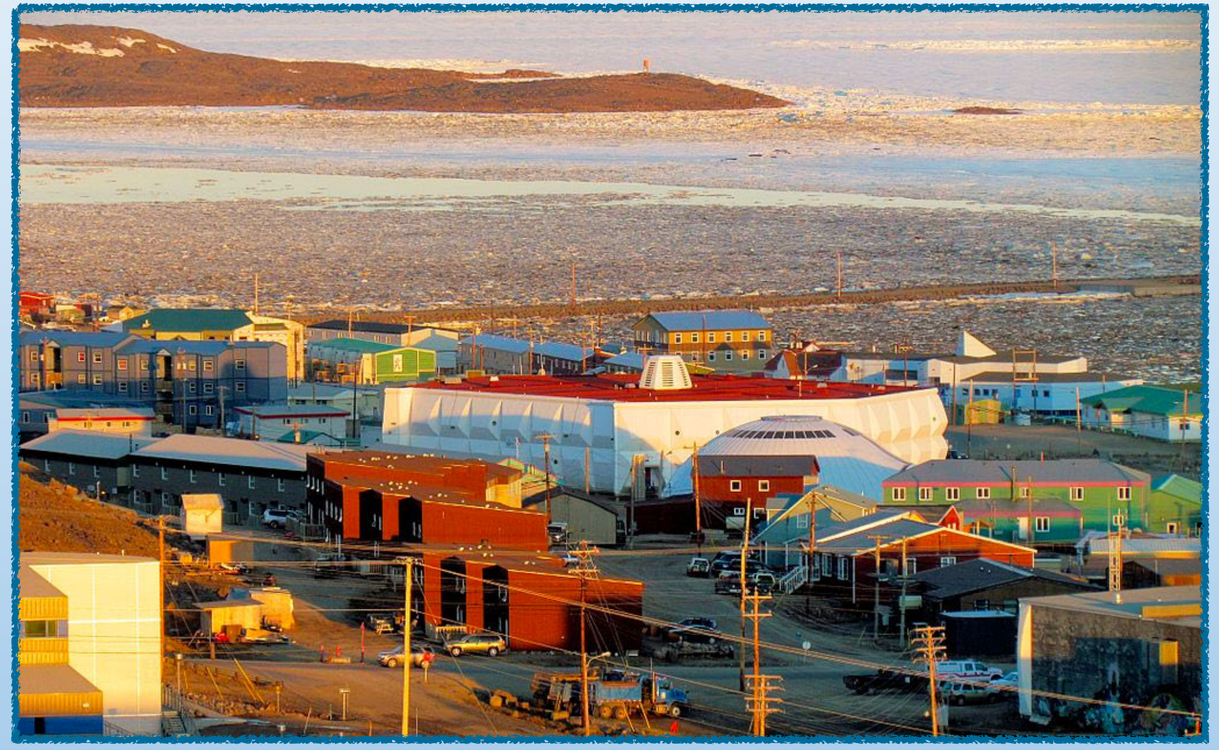

Photo Attribution: ADialla

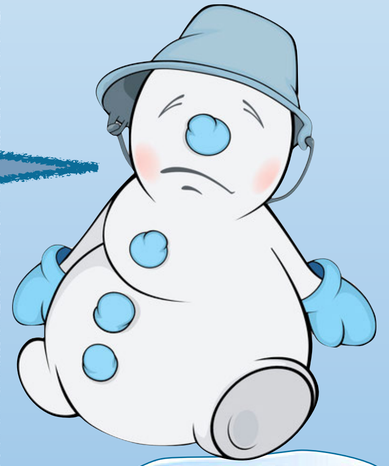

This is Iqaluit (i-ca-lu-it). What can you see? What does the Canadian flag look like?

BACK

NEXT

Finland

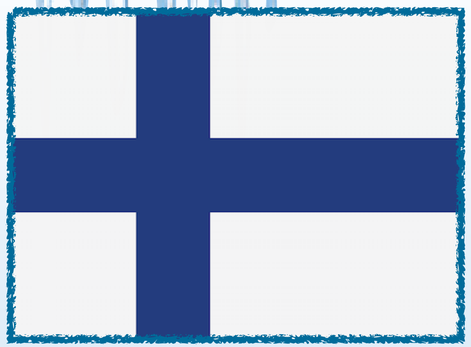

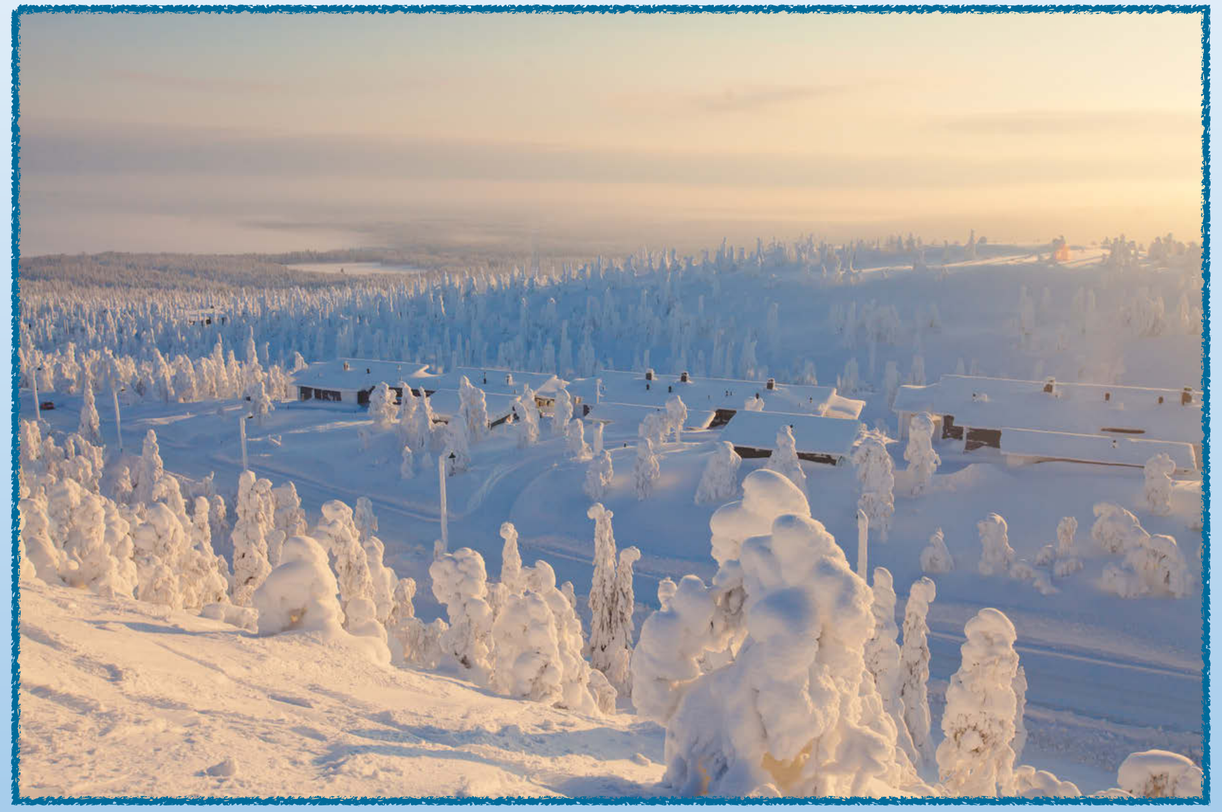

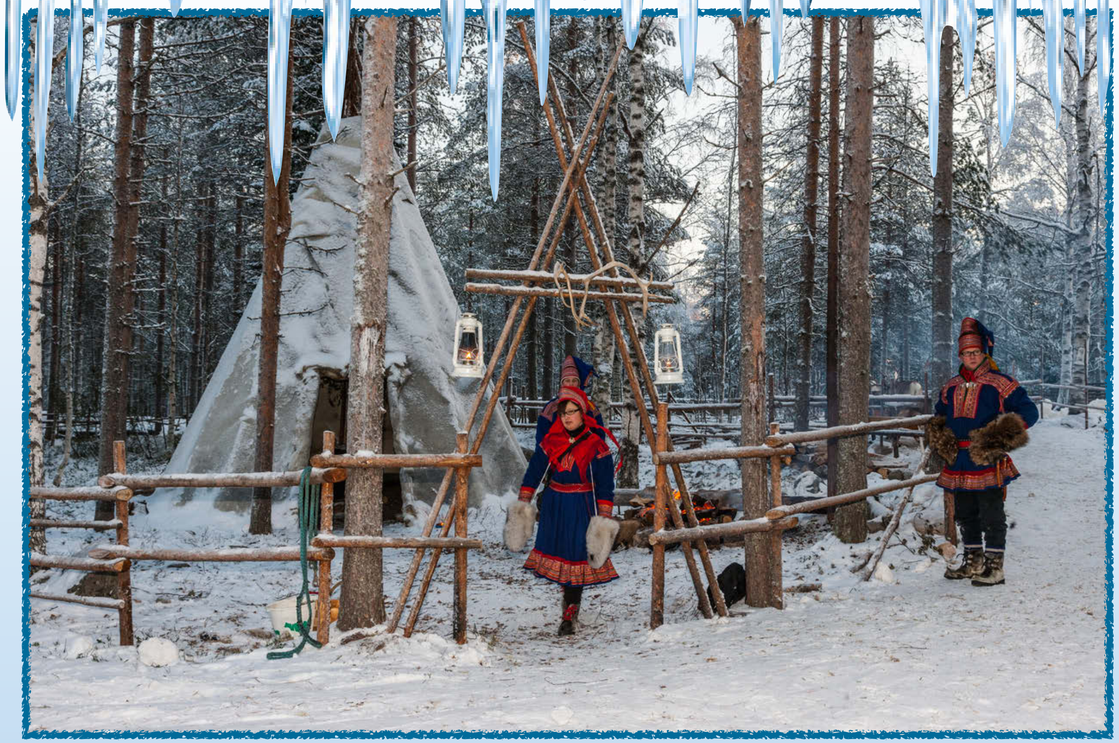

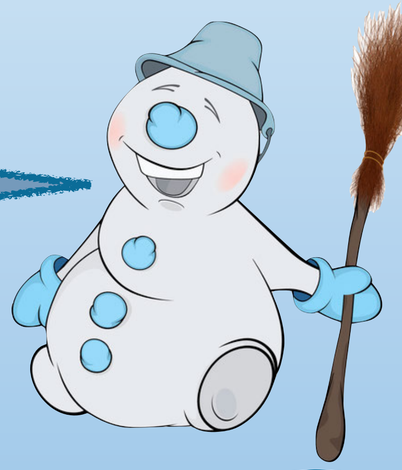

This is Rovaniemi (ro-ven-i-may). What can you see? What does the Finnish flag look like?

BACK

NEXT

Sweden

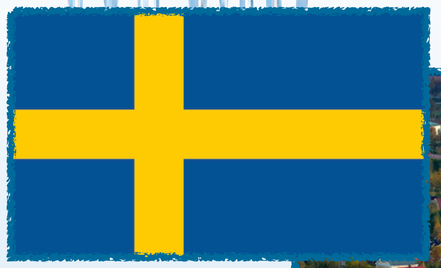

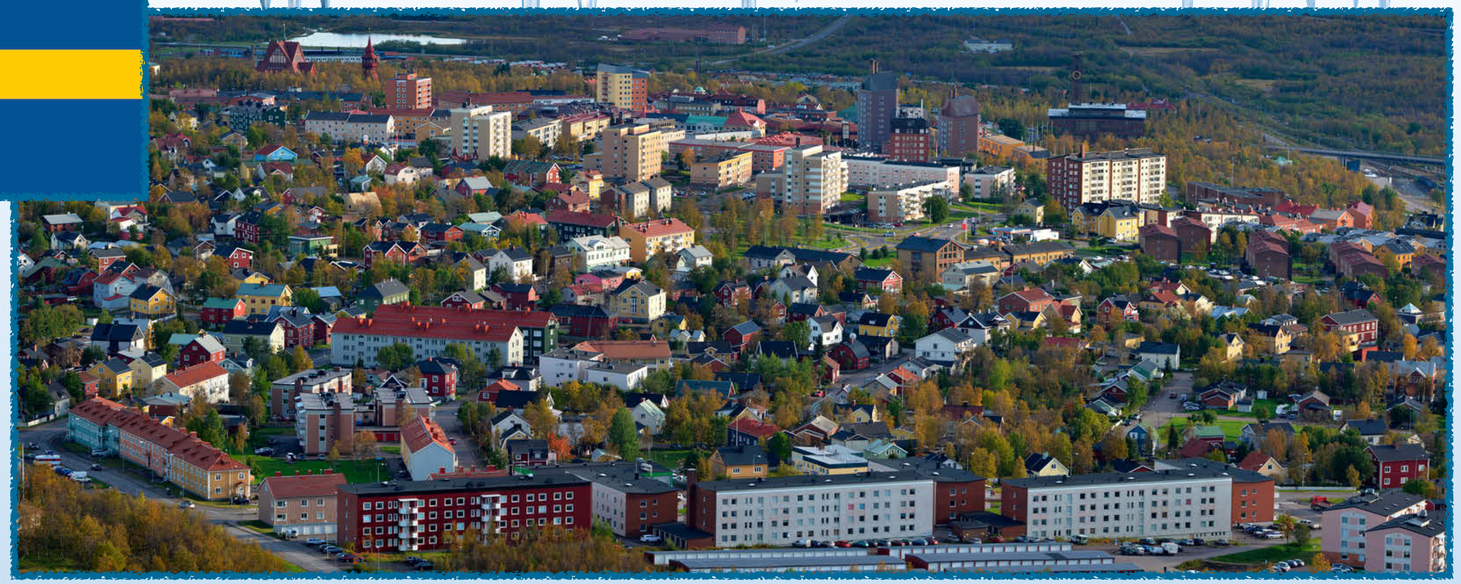

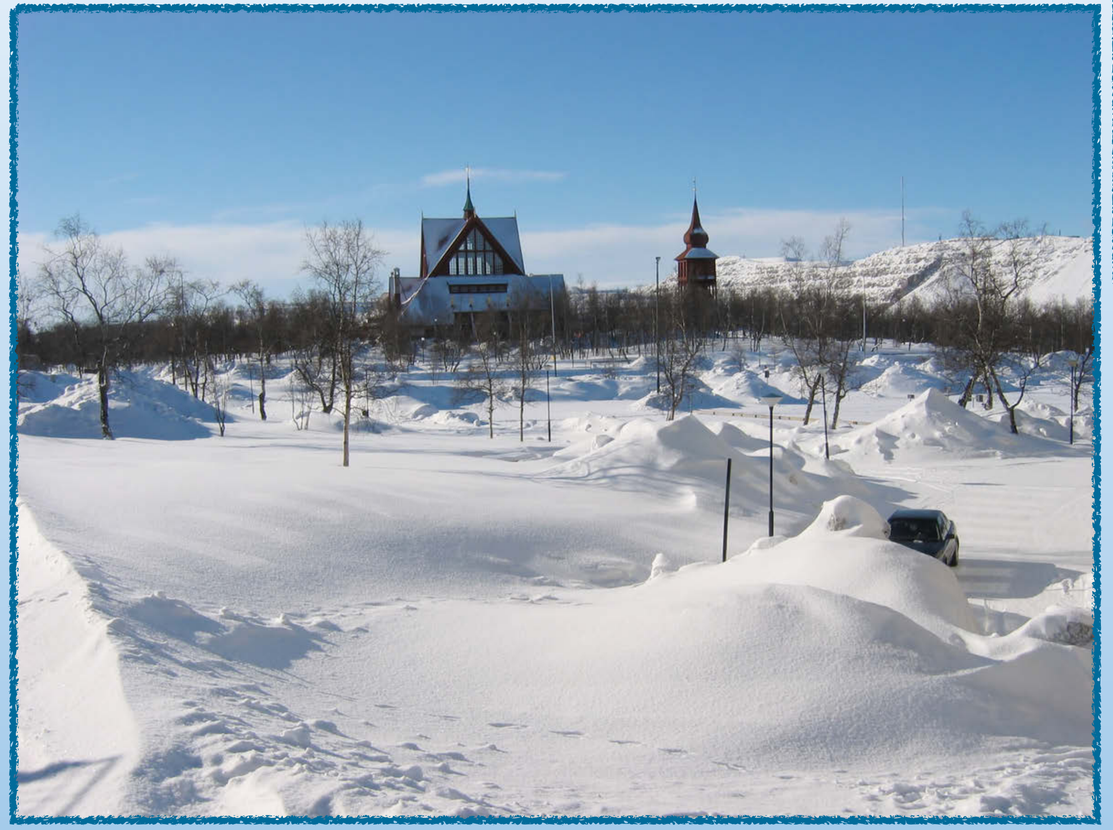

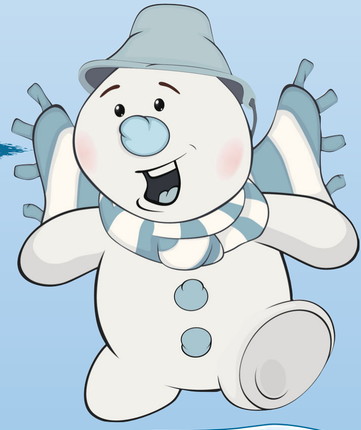

This is Kiruna.
What can you see?
What does the
Swedish flag look like?

BACK

NEXT

Norway

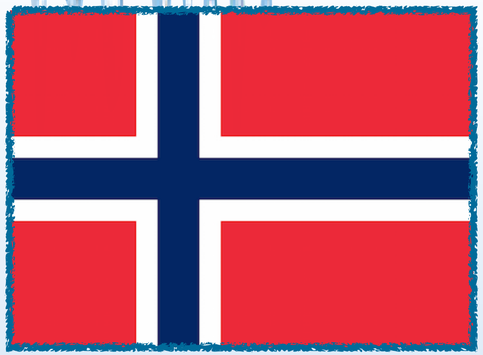

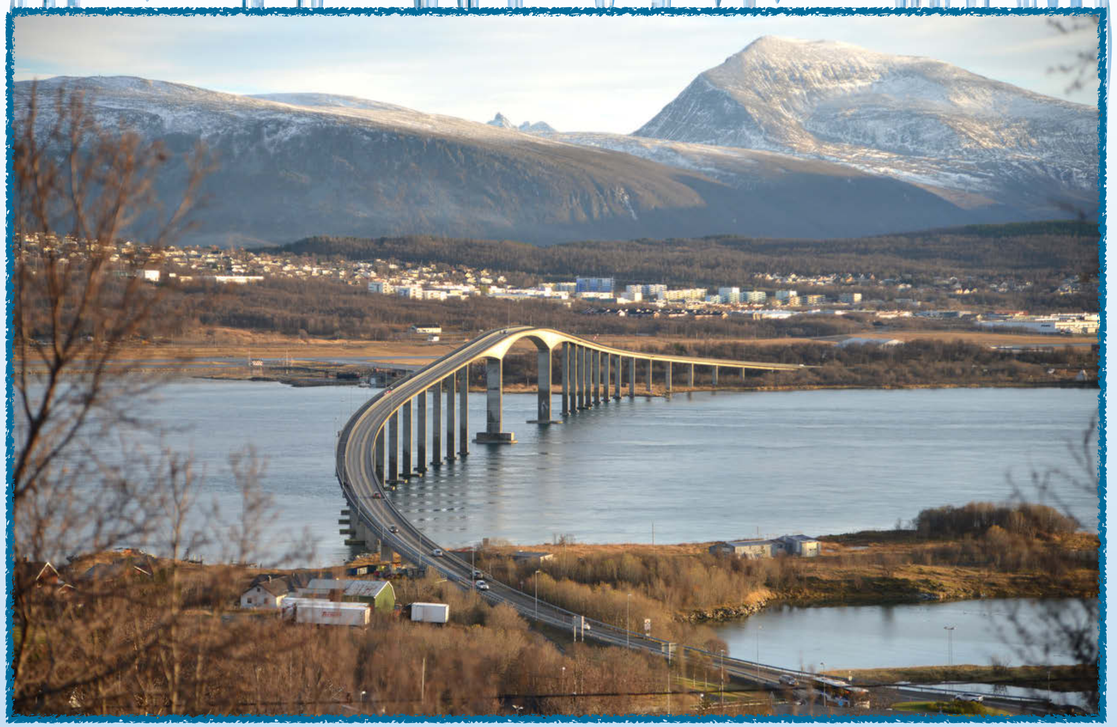

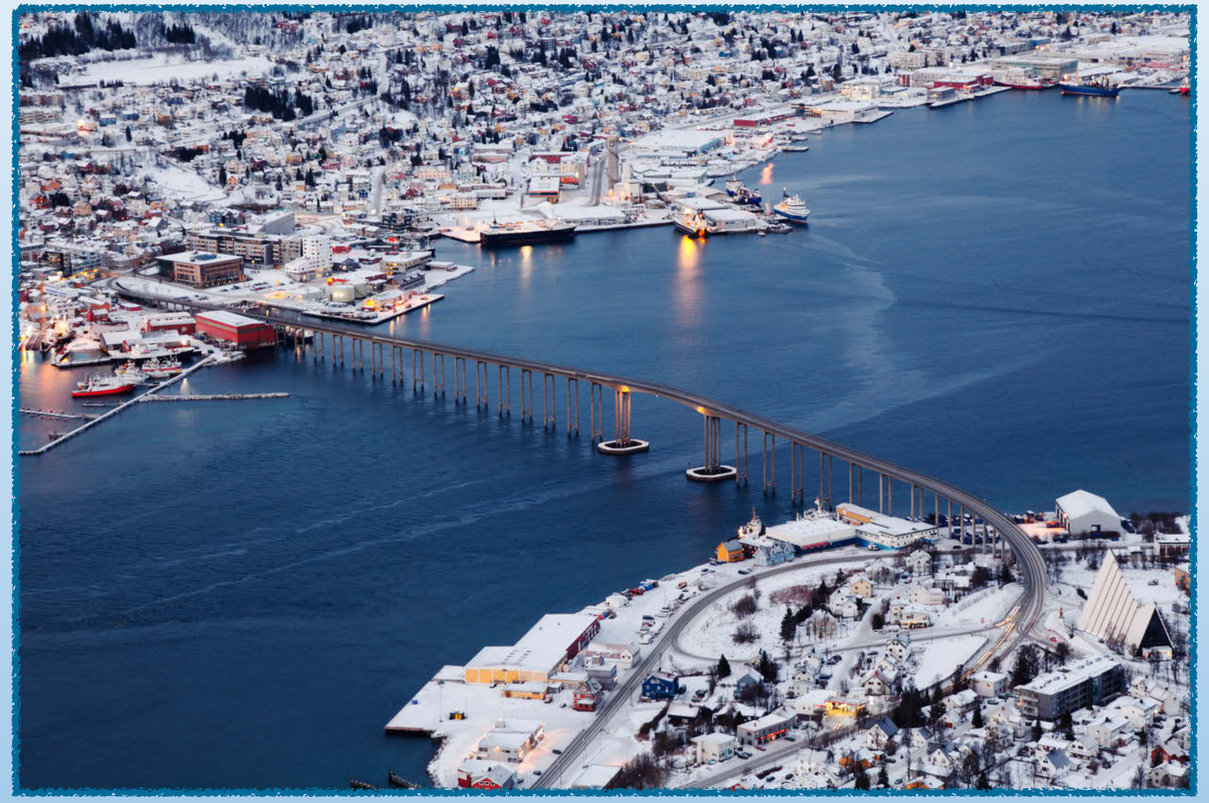

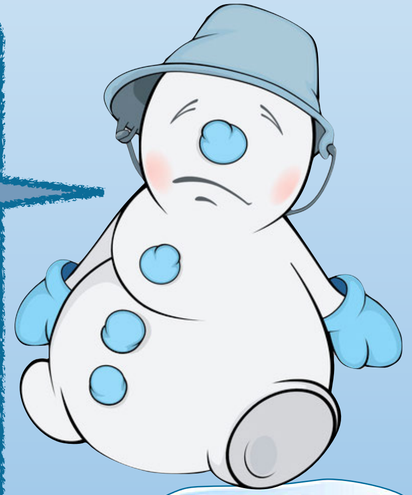

This is Tromso. What can you see? What does the Norwegian flag look like?

BACK

NEXT

Russia

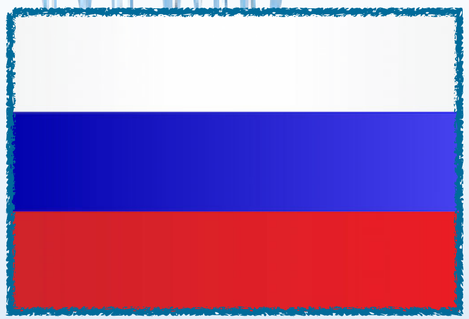

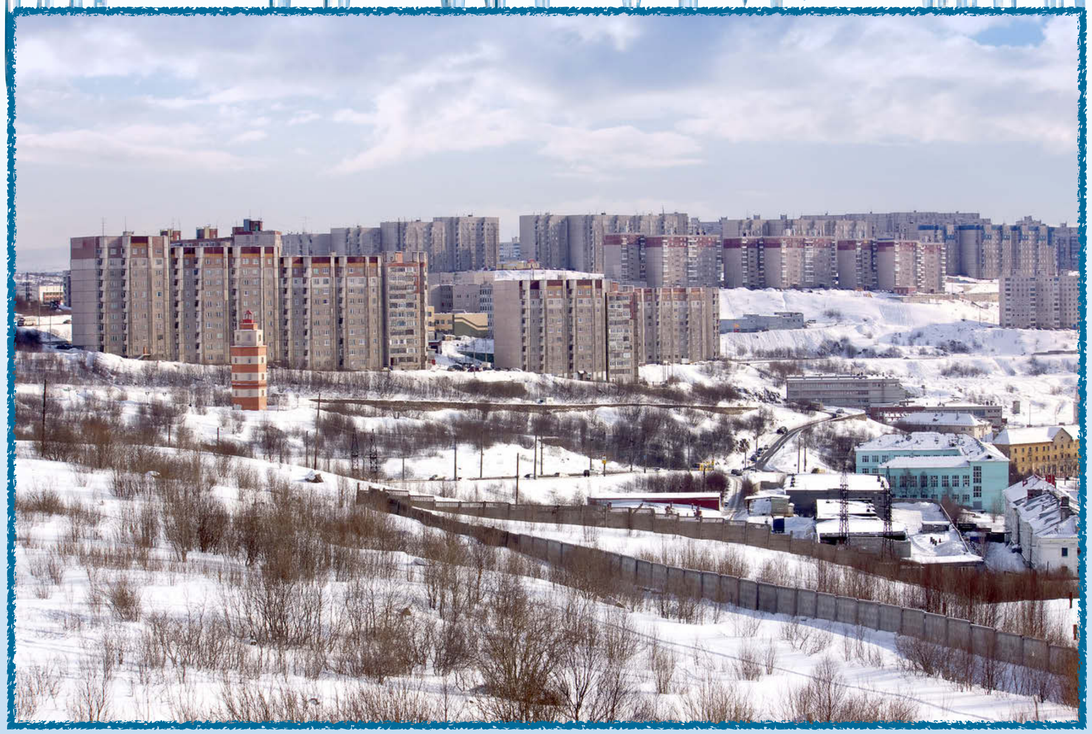

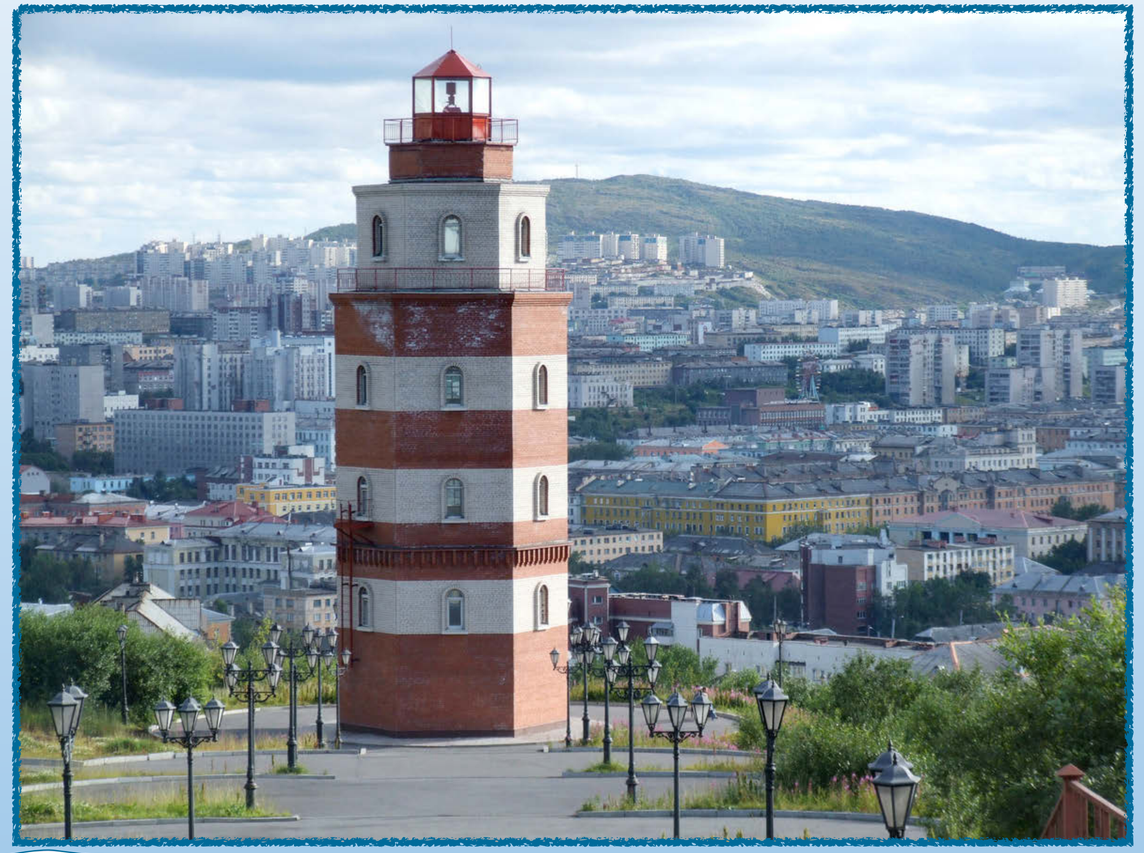

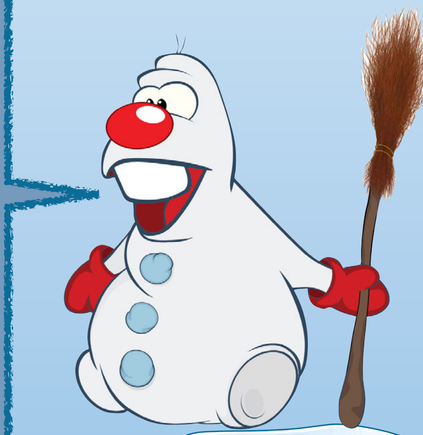

This is Murmansk (mer-men-sk). What can you see?
What does the Russian flag look like?

BACK

NEXT

Plenary

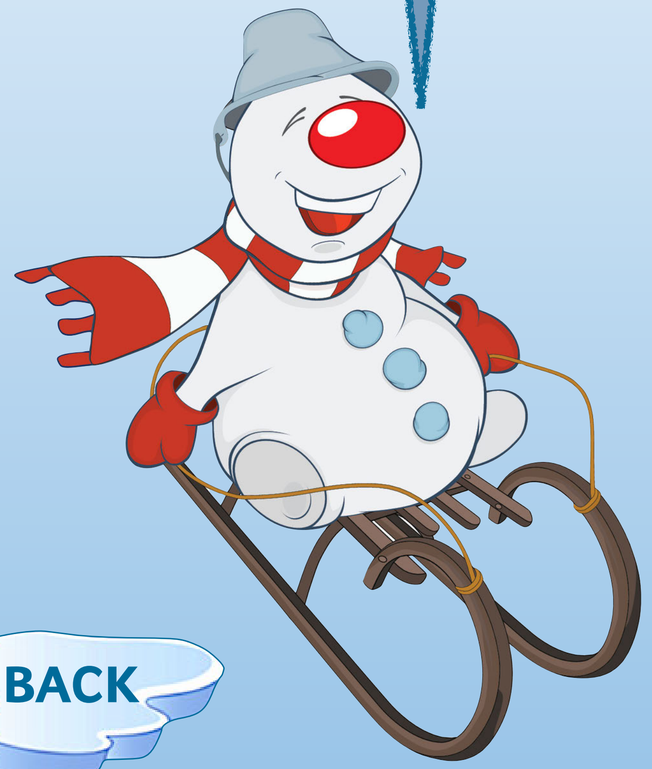

Can you remember the names of the countries in the Arctic circle. What letters are missing here?

Al_s_a

C_n_da

_or_ay

F_n_a_d

S_e_en

_us_ia

G_e_nla_d

BACK

NEXT

Plenary

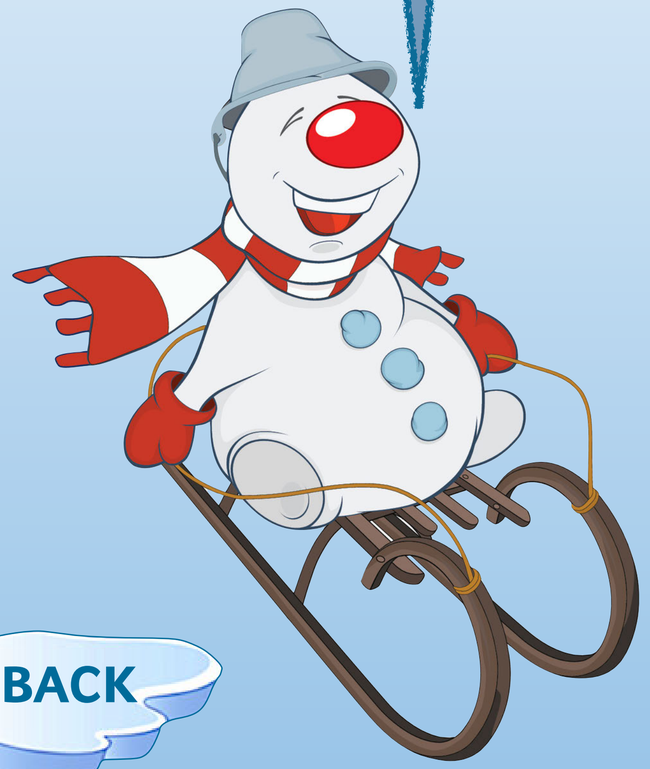

Did you get the correct letters?

Alaska

Canada

Norway

Finland

Sweden

Russia

Greenland

BACK

NEXT