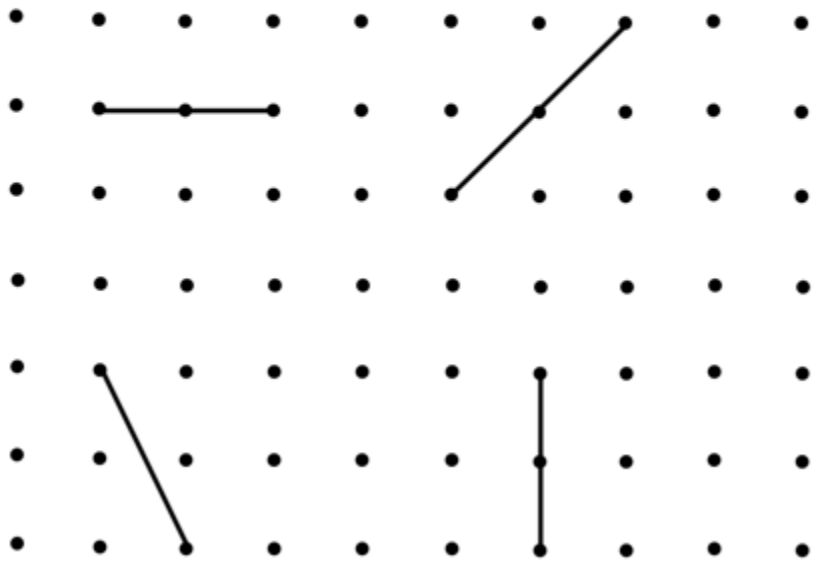

Draw a line along the dots to make a right-angle with each of these lines:

How many right angles can you see in this image?

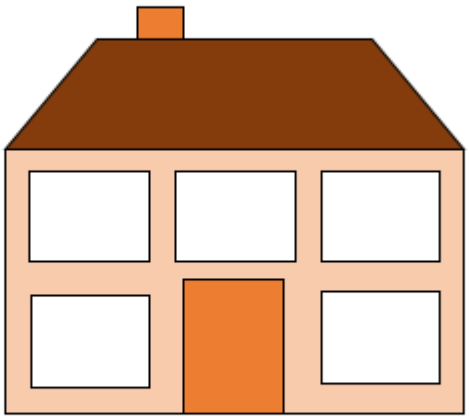

Can you create your own image with the same number of right angles?

True or False?

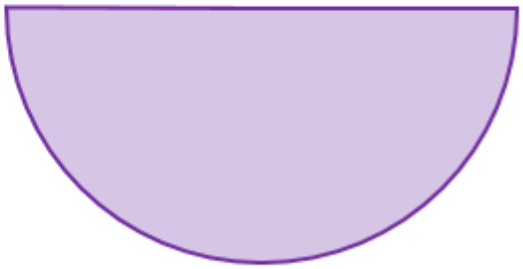

This shape has two right-angles.

Explain your answer.

This is true/false because