Mon 1st Maths— Draw bar charts Bronze

Use the data to create your own bar charts

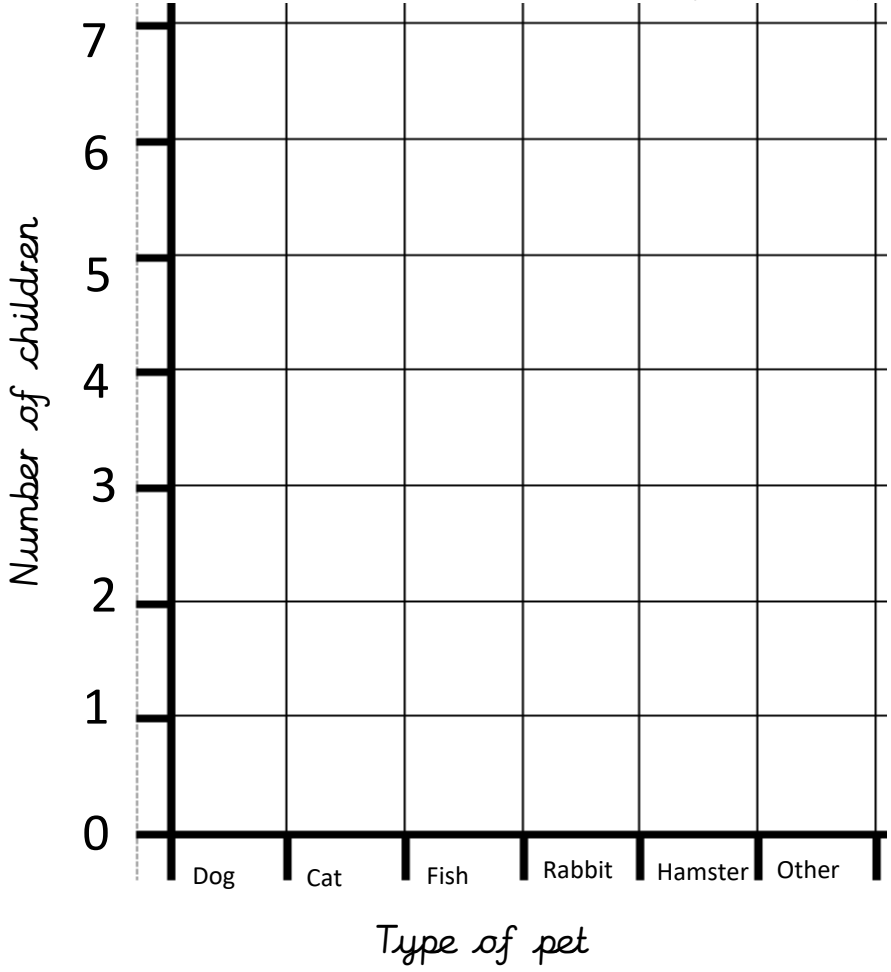

Bar Chart to show children's favourite pets

Children's favourite pet

- Dog - 5
- Cat - 3
- Fish - 1
- Rabbit - 7
- Hamster - 5
- Other - 4

Which pet was the most Popular? _____

Which pet was the 2nd most popular? _____

How many children chose Rabbit? _____

How many children chose cat or fish? _____

How many more children chose Dog than cat? _____

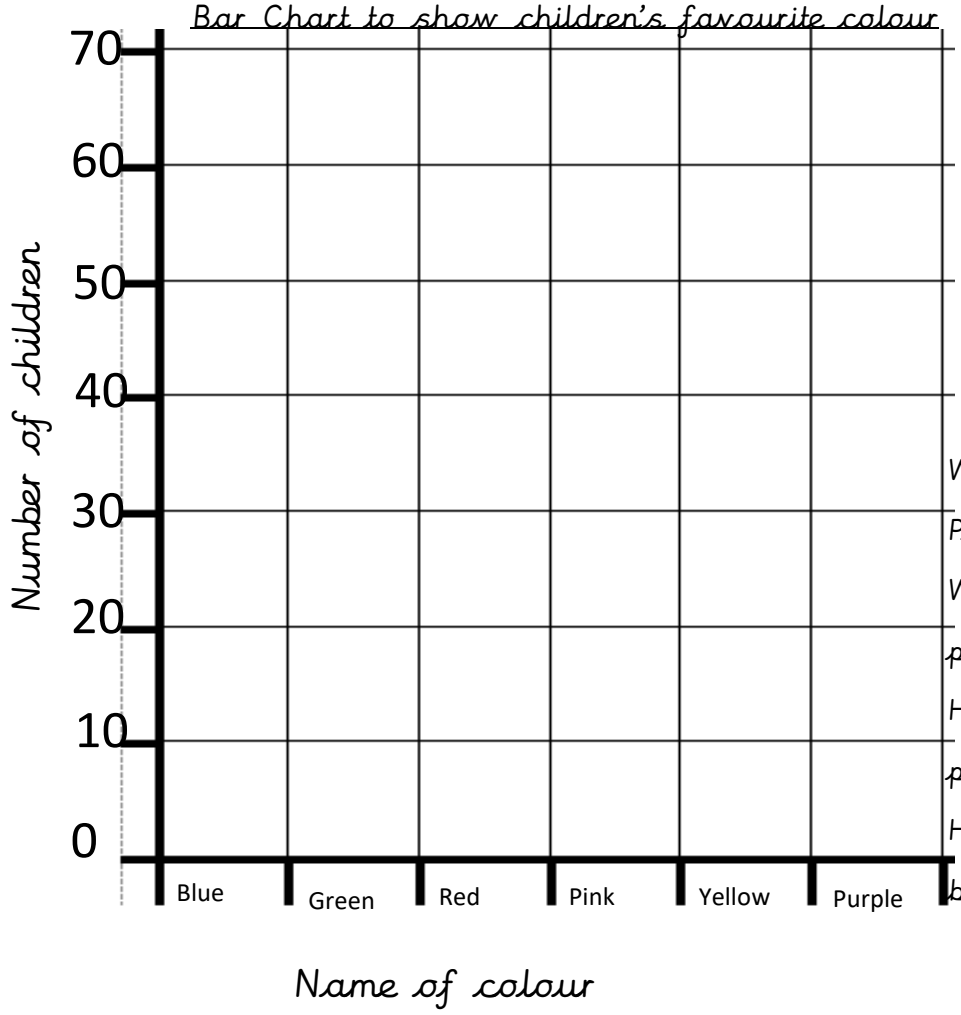

Bar Chart to show children's favourite colour

Children's favourite colour

- Blue - 20
- Green - 0
- Red - 50
- Pink - 30
- Yellow - 60
- Purple - 40

Which colour was the least Popular? _____

Which colour was the 2nd least popular? _____

How many children chose pink? _____

How many children chose blue or red? _____

Mon 1st Maths— Draw bar charts Silver

Use the data to create your own bar charts

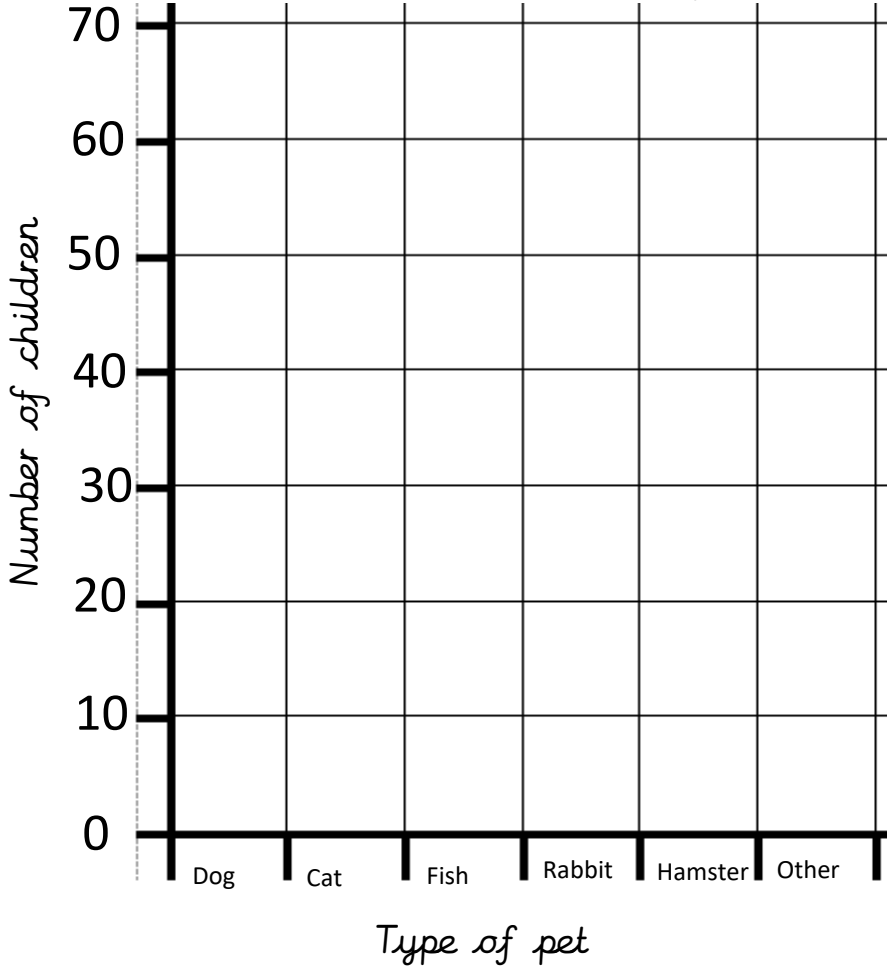

Bar Chart to show children's favourite

Children's favourite pet

- Dog - 50
- Cat - 30
- Fish - 10
- Rabbit - 70
- Hamster - 45
- Other - 25

Which pet was the most Popular? _____

Which pet was the 2nd most popular? _____

How many children chose Rabbit? _____

How many children chose cat or fish? _____

How many more children chose Dog than cat? _____

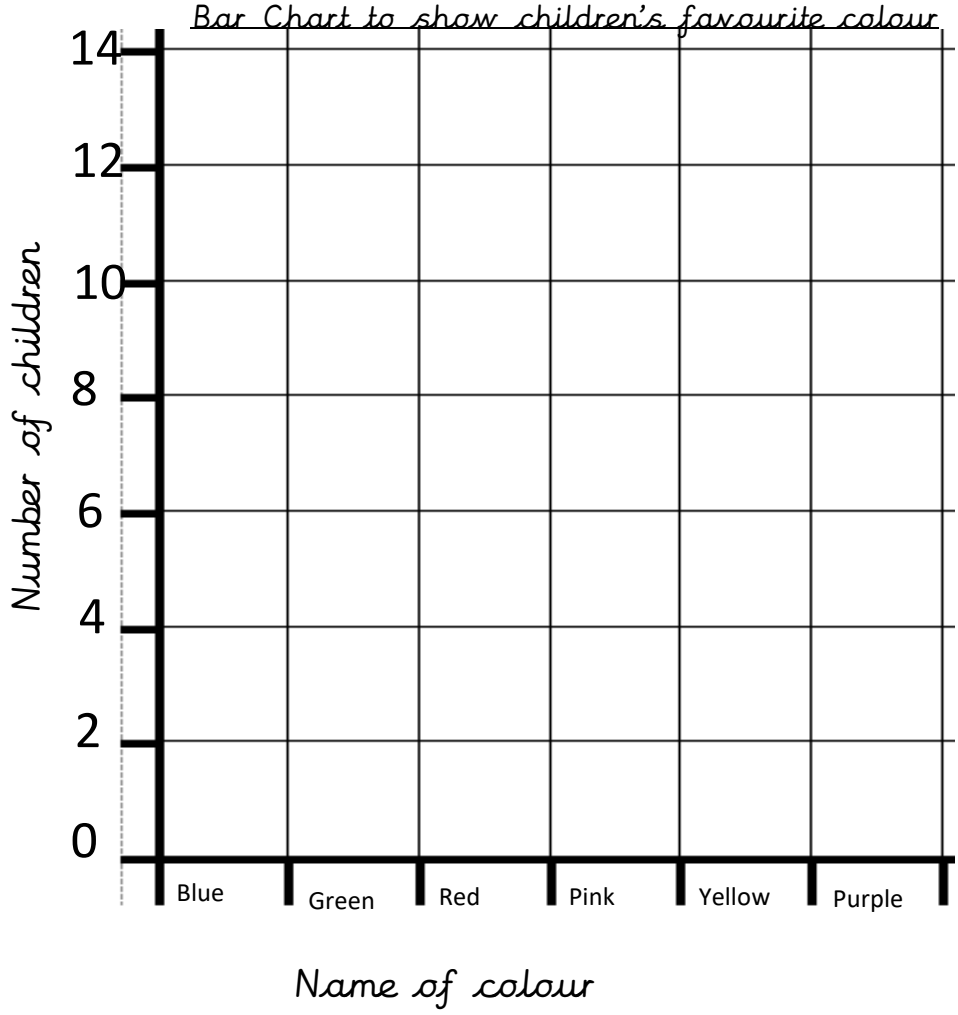

Bar Chart to show children's favourite colour

Children's favourite colour

- Blue - 6
- Green - 8
- Red - 2
- Pink - 4
- Yellow - 12
- Purple - 3

Which colour was the least Popular? _____

Which colour was the 2nd least popular? _____

How many children chose pink? _____

How many children chose blue or red? _____

Mon 1st Maths— Draw bar charts Gold

Use the data to create your own bar charts

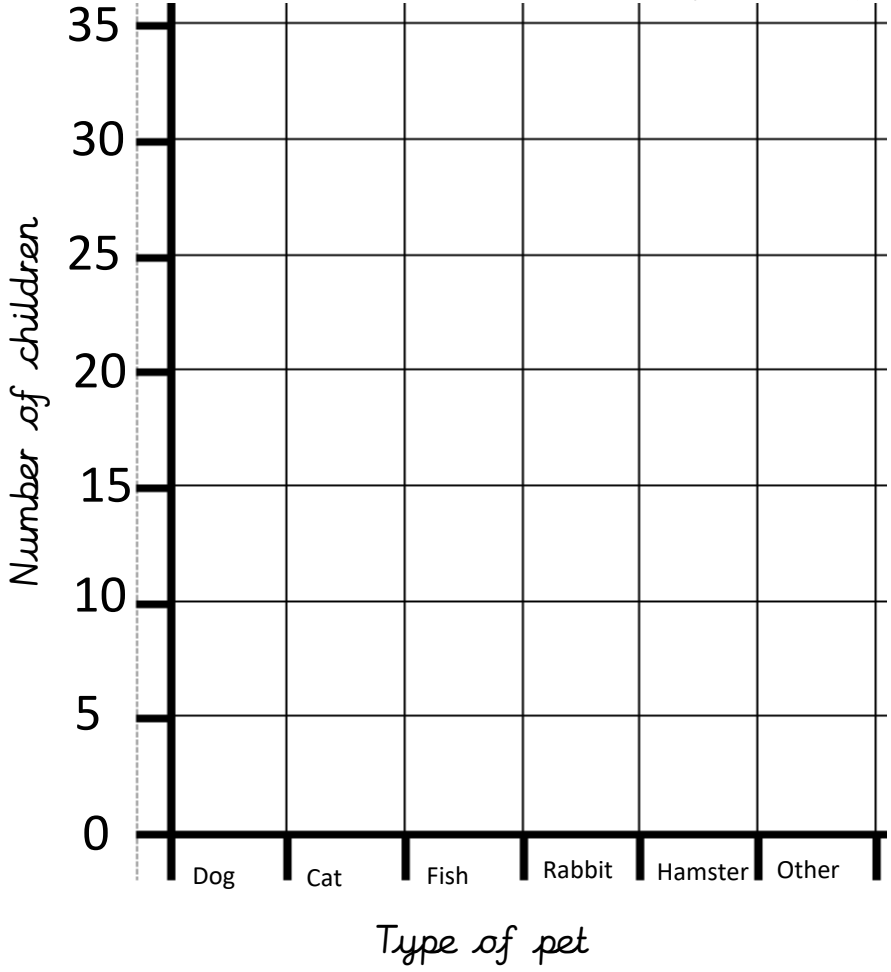

Bar Chart to show children's favourite pets

Children's favourite pet

- Dog - 35
- Cat - 30
- Fish - 10
- Rabbit - 30
- Hamster - 5
- Other - 25

Which pet was the most Popular? _____

Which pet was the 2nd most popular? _____

How many children chose Rabbit? _____

How many children chose cat or fish? _____

How many more children chose Dog than cat? _____

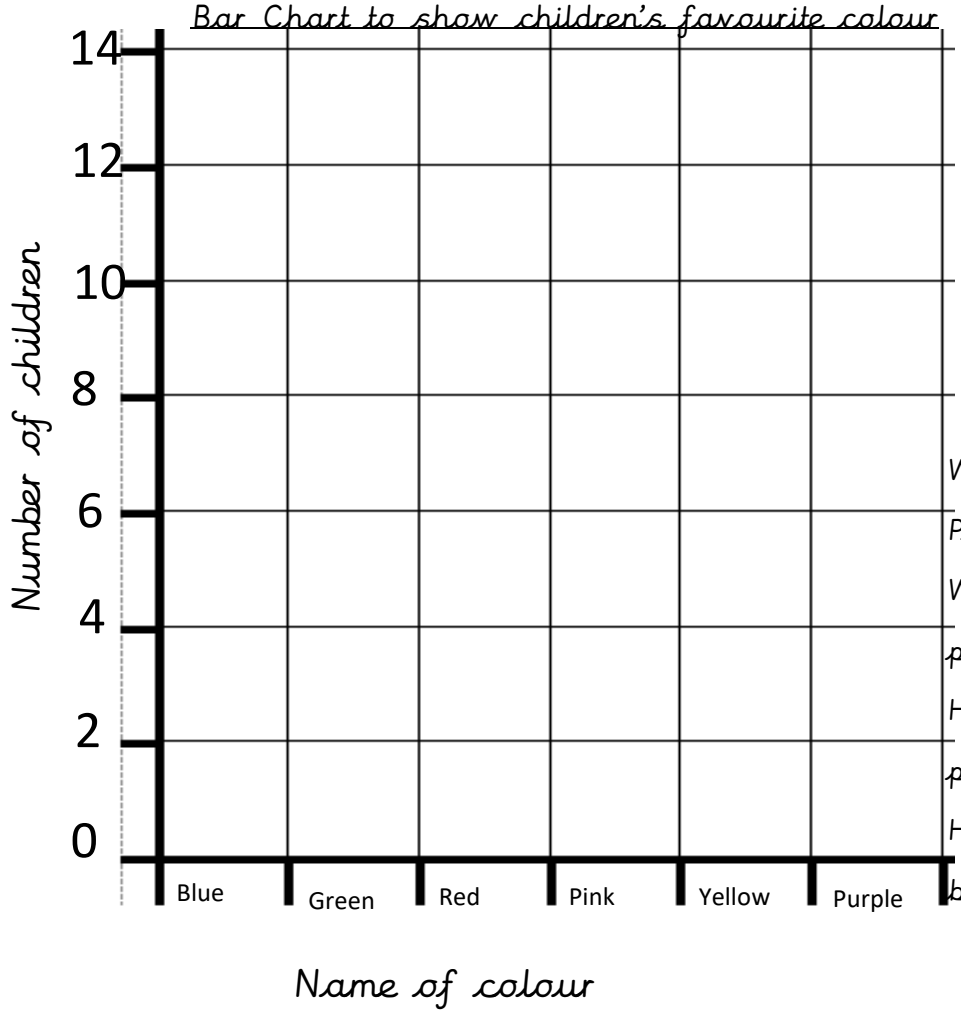

Bar Chart to show children's favourite colour

Children's favourite colour

- Blue - 10
- Green - 7
- Red - 3
- Pink - 1
- Yellow - 9
- Purple - 8

Which colour was the least Popular? _____

Which colour was the 2nd least popular? _____

How many children chose pink? _____

How many children chose blue or red? _____