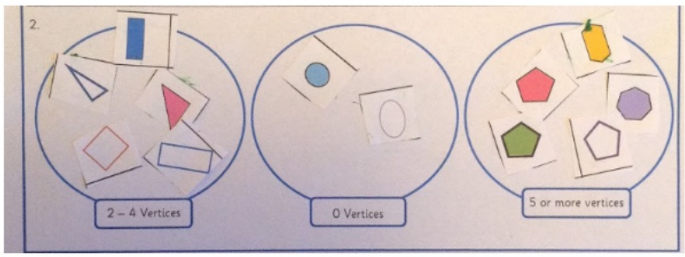

Yesterday we were sorting 2d shapes into groups

You counted vertices very carefully

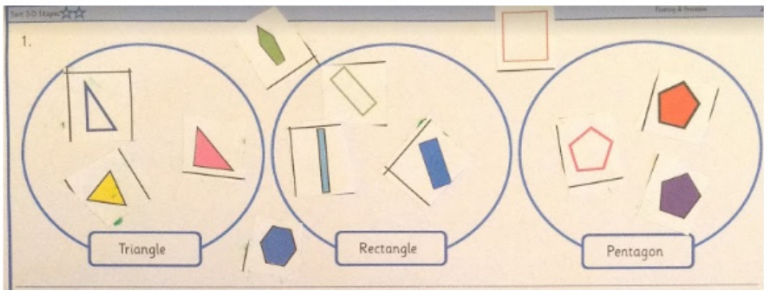

You recognised the square

You recognised different types of triangles

Count the sides and vertices carefully when the shape looks a little different

WALT: Name and find 3d shapes

https://www.bbc.co.uk/bitesize/topics/zjv39j6/articles/zcsjqty

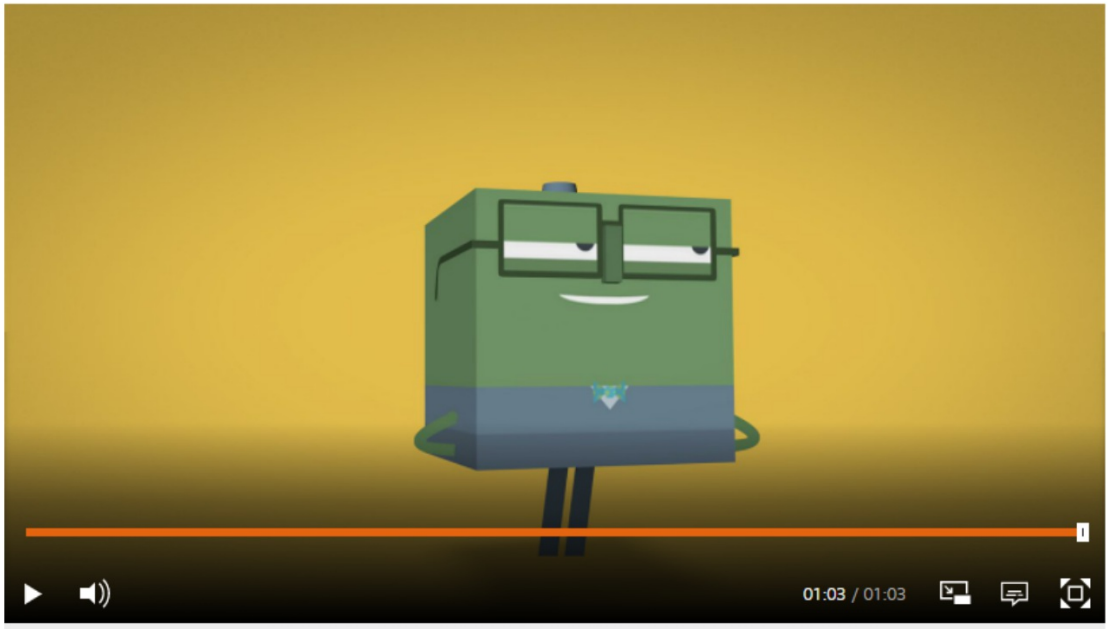

WALT: Name and find 3d shapes

2d shapes are flat

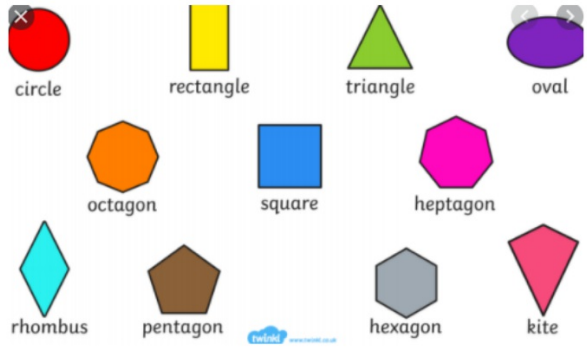

3d shapes are not flat

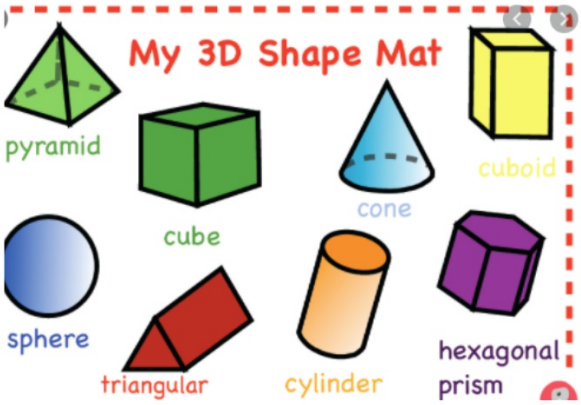

WALT: Name and find 3d shapes

How many 2d shapes can we see?

How many 3d shapes can we see?

2d	3d

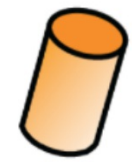
cylinder

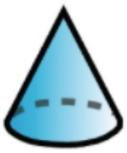
cone

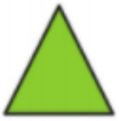
triangle

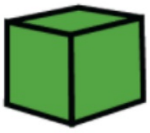
cube

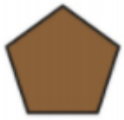
pentagon

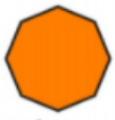
octagon

WALT: Name and find 3d shapes https://www.youtube.com/watch EiotU

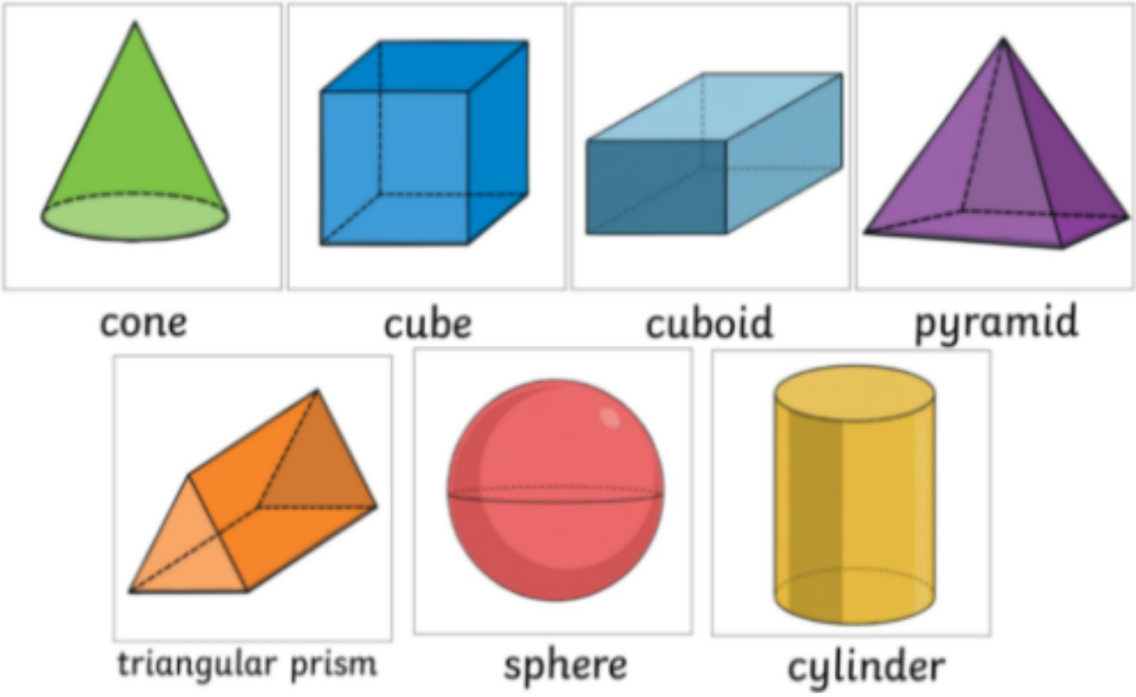

Spotlight - can we find the different 3d shapes?