Yesterday, we were counting pounds and pence

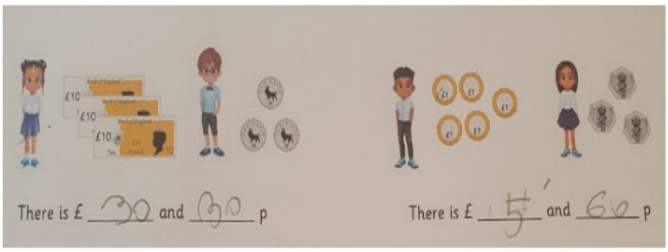

You counted pounds and pence separately

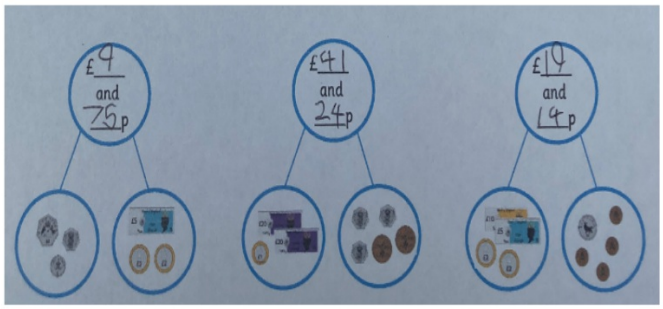

You counted parts and brought them together

Always check if the coins are pounds or pence

WALT: Select the correct amount of money

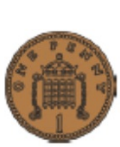

Point to the coin or note that I say

1p
one penny

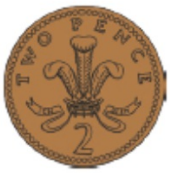

2p
two pence

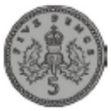

5p
five pence

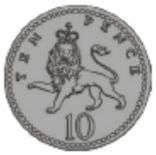

10p
ten pence

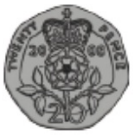

20p
twenty pence

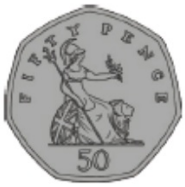

50p
fifty pence

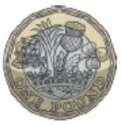

£1
one pound

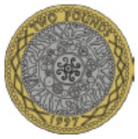

£2
two pounds

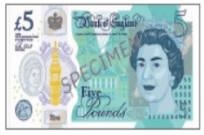

£5
five pounds

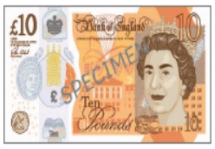

£10
ten pounds

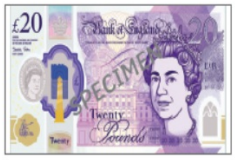

£20
twenty pounds

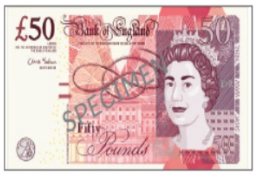

£50
fifty pounds

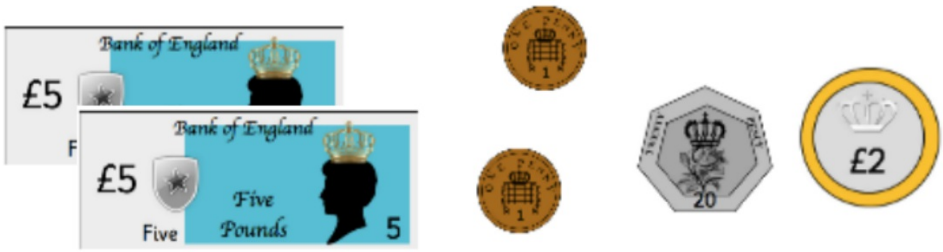

WALT: Select the correct amount of money

Can you draw this money in the correct group

Pounds

Pence

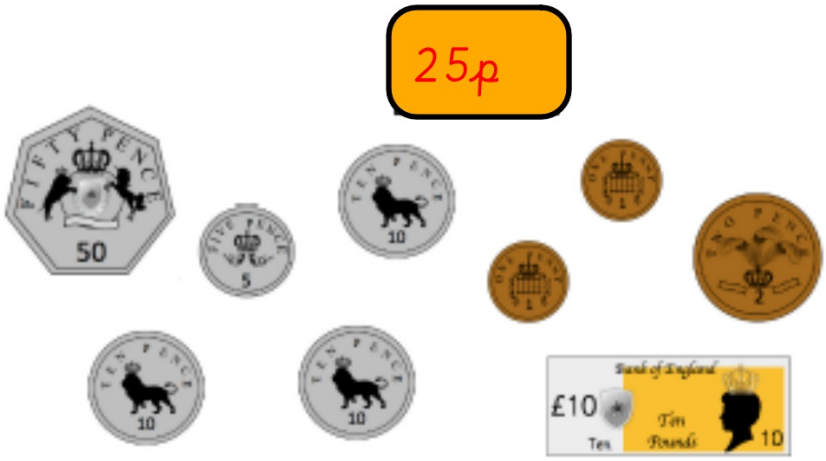

WALT: Select the correct amount of money

Can you circle the coins to make the correct amount?

25p

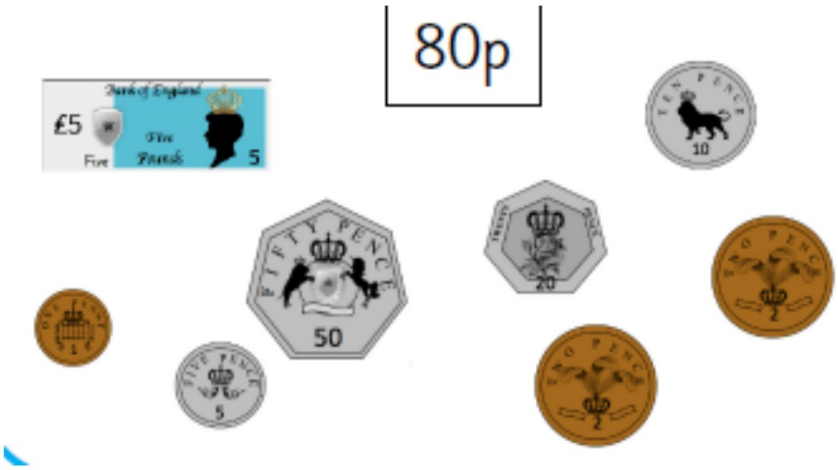

WALT: Select the correct amount of money

Can you circle the coins to make the correct amount?

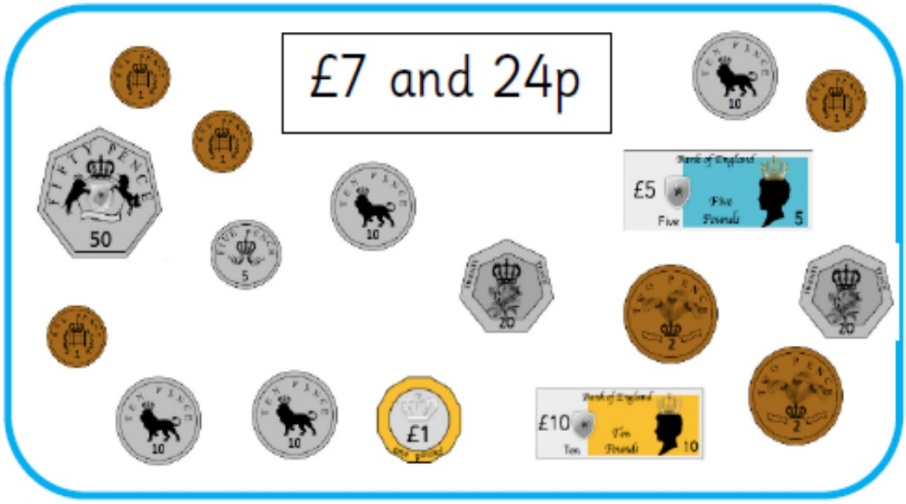

WALT: Select the correct amount of money

Can you circle the coins to make the correct amount?

How many pence make up a pound?