Count in fractions

1

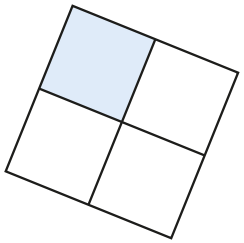

Dani colours part of this shape.

a) What fraction of the shape has Dani coloured? $\frac{1}{4}$

b) Colour another small square.

What fraction of the shape is now coloured? $\frac{2}{4}$

c) Colour another small square.

What fraction of the shape is now coloured? $\frac{3}{4}$

d) Colour another small square.

What fraction of the shape is now coloured? $\frac{4}{4}$

2

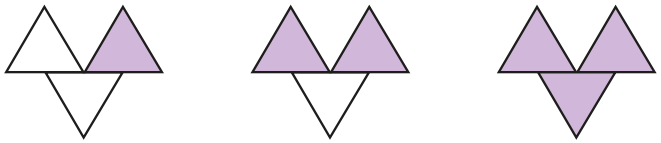

What fraction of each shape is shaded?

$\frac{1}{3}$ $\frac{2}{3}$ $\frac{3}{3}$

Say the fractions out loud to a partner.

3

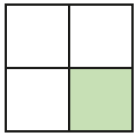

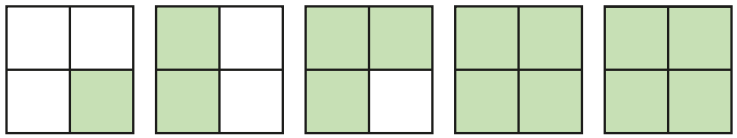

Huan is colouring squares to make a sequence.

What fraction of each diagram is coloured?

Count the fractions out loud and continue the sequence.

$\frac{1}{4}$ $\frac{2}{4}$ $\frac{3}{4}$ $\frac{4}{4}$ $\frac{5}{4}$

© White Rose Maths 2019

4

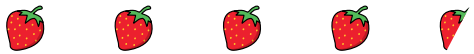

Aisha is counting pieces of fruit.

How many strawberries are there altogether?

There are $4\frac{1}{2}$ strawberries.

5

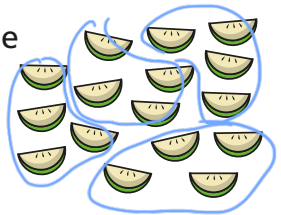

The children in the class would like a whole apple each.

How many whole apples can be made from these quarters?

4 whole apples can be made.

6 Write the missing fractions.

a)

5	$5\frac{1}{4}$	$5\frac{2}{4}$	$5\frac{3}{4}$	6	$6\frac{1}{4}$	$6\frac{2}{4}$

b)

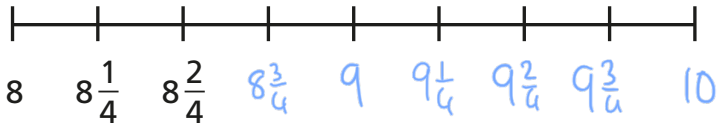

7

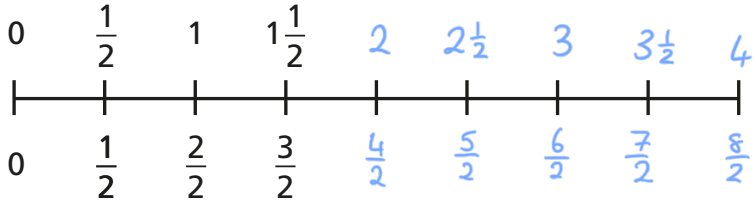

Complete the number line.

What is the same? What is different?

8

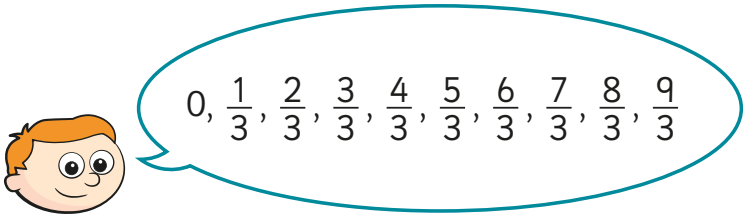

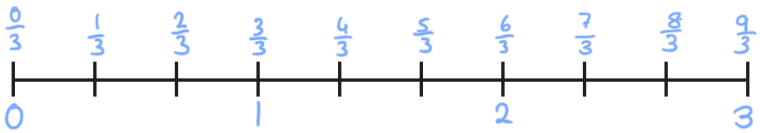

Ron is counting to 3 in thirds.

Is Ron correct? Yes

Use the number line to show how you know this.

© White Rose Maths 2019