Symmetry

White Rose MATHS

1

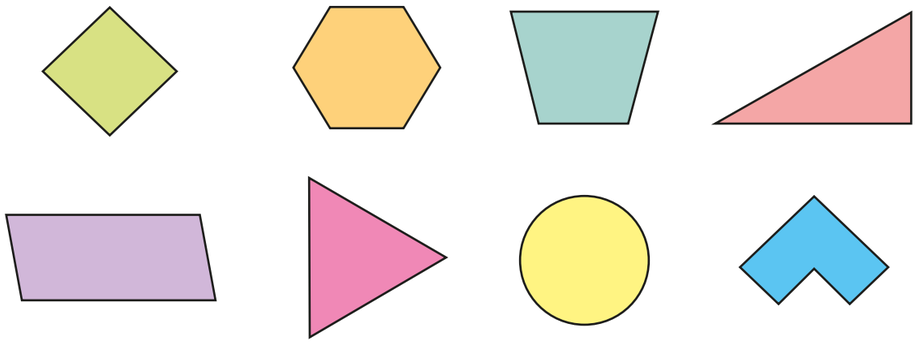

Tick the shapes that have at least one line of symmetry.

2

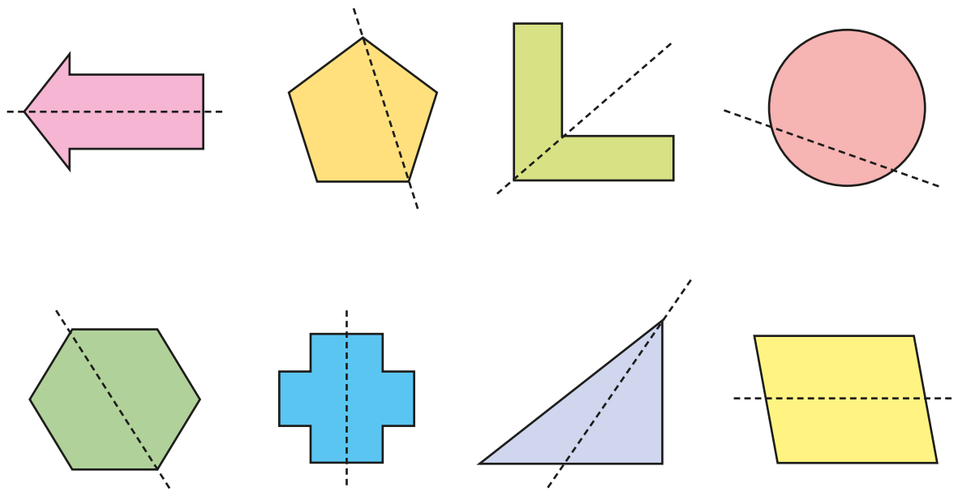

Tick the shapes that show a correct line of symmetry.

How did you know which shapes to tick?

3 Draw one line of symmetry on each shape.

a)

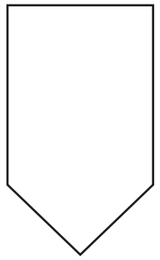

c)

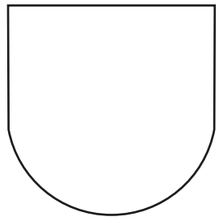

b)

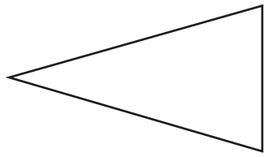

d)

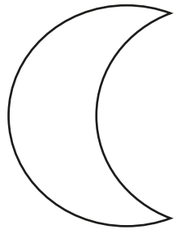

4

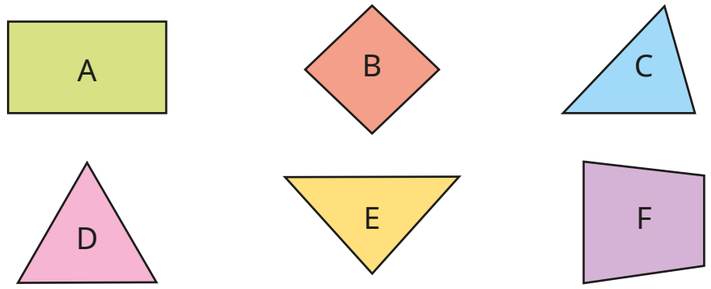

Sort the shapes into the table.

The first one has been done for you.

	1 line of symmetry	More than 1 line of symmetry	No lines of symmetry
Triangle			
Quadrilateral		A	

© White Rose Education 2024

5 Shade squares to make the patterns symmetrical.

a)

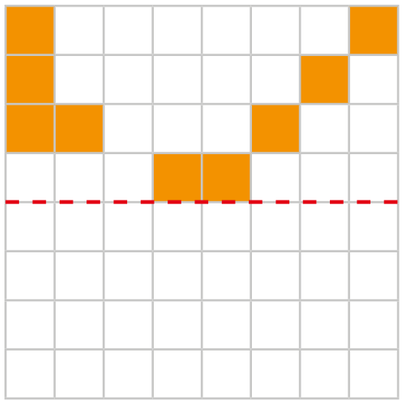

c)

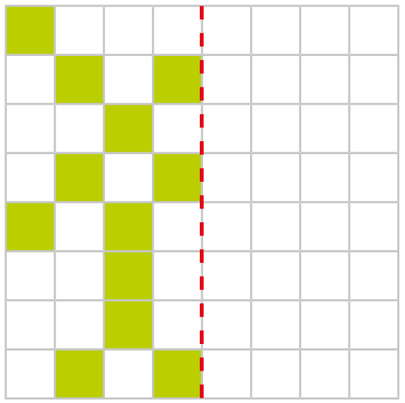

b)

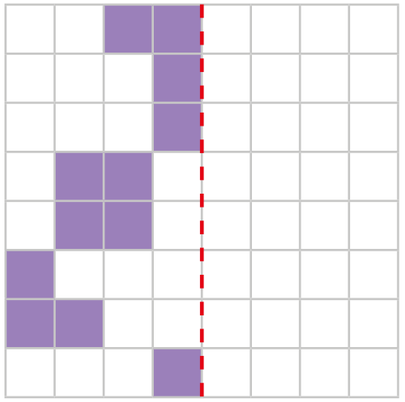

d)

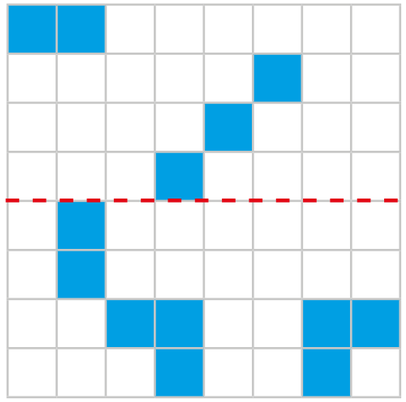

Compare methods with a partner.

6 Shade squares to make the patterns symmetrical.

a)

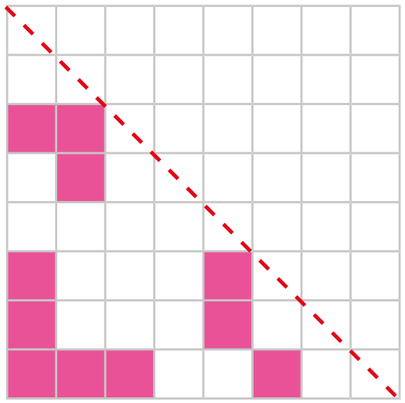

b)

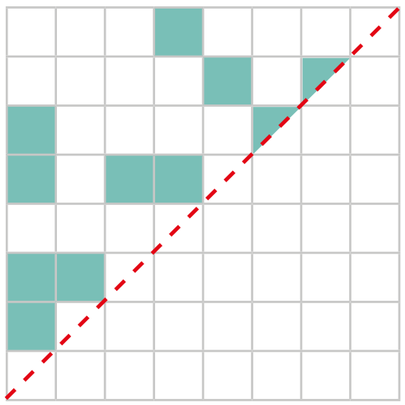

7 Complete the shapes according to the lines of symmetry.

Label each drawing with the name of the shape.

a)

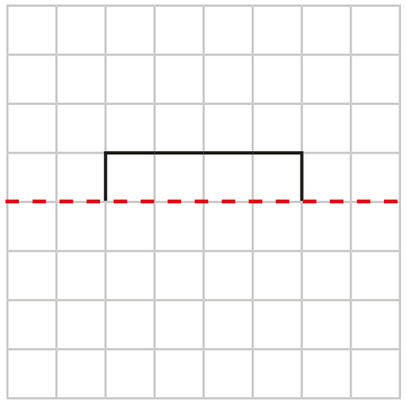

c)

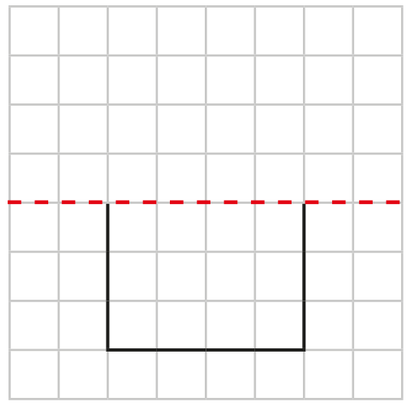

b)

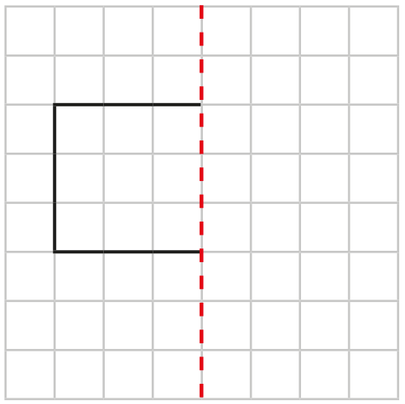

d)

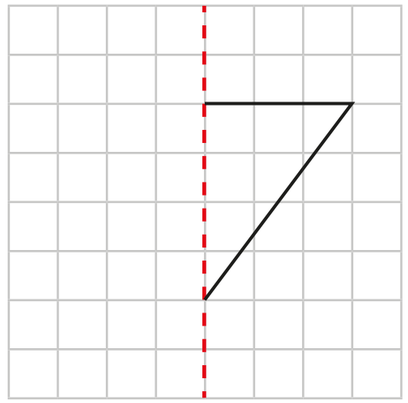

© White Rose Education 2024